Name: _____

Geometry

Compare Two- and Three-Dimensional Shapes

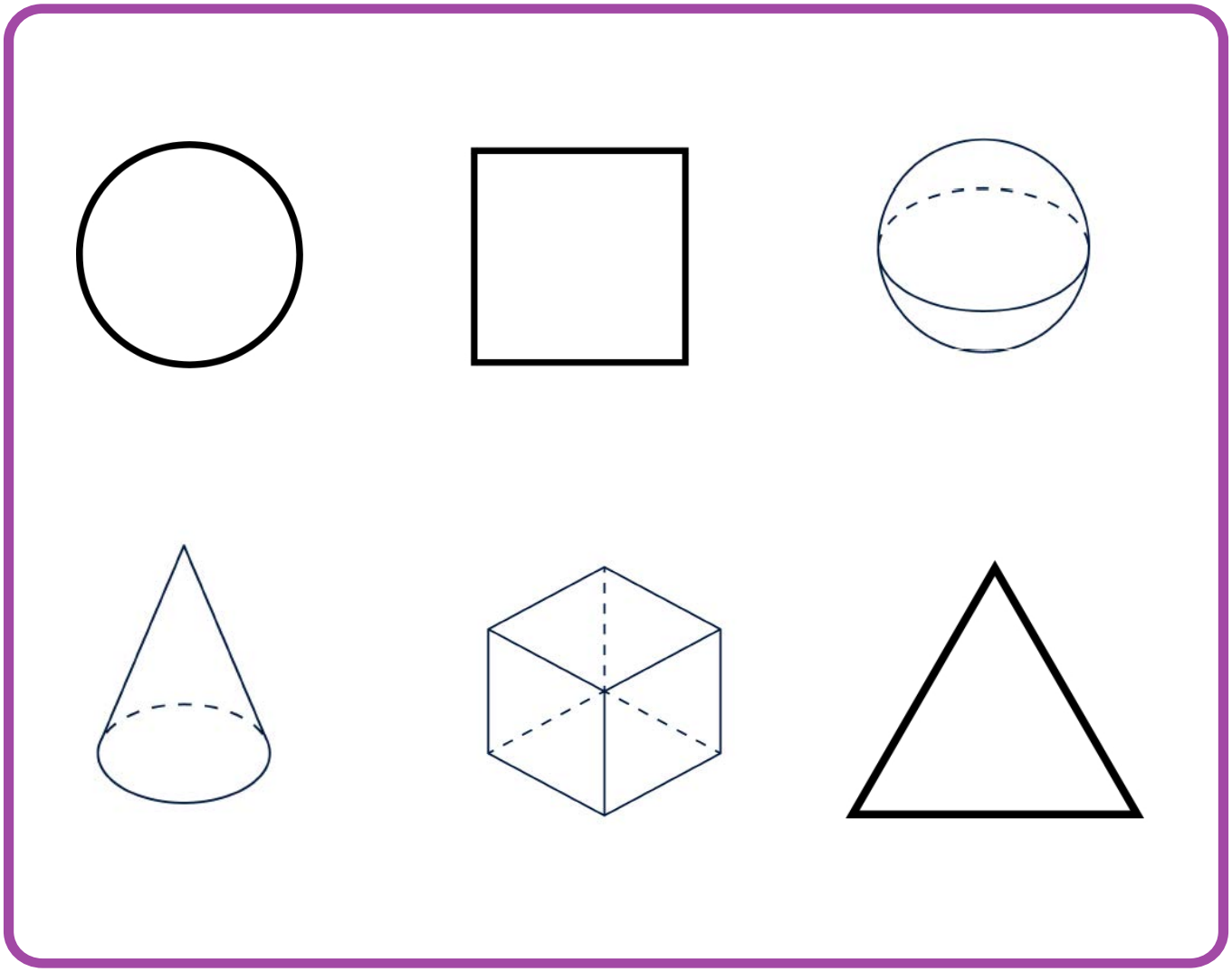

Circle all of the two-dimensional shapes.

CCSS: K.G.A.3

Copyright © 2018 MathDiscovery.com. All Rights Reserved.
Visit https://www.mathdiscovery for more worksheets.

Name: _____

Geometry

Compare Two- and Three-Dimensional Shapes

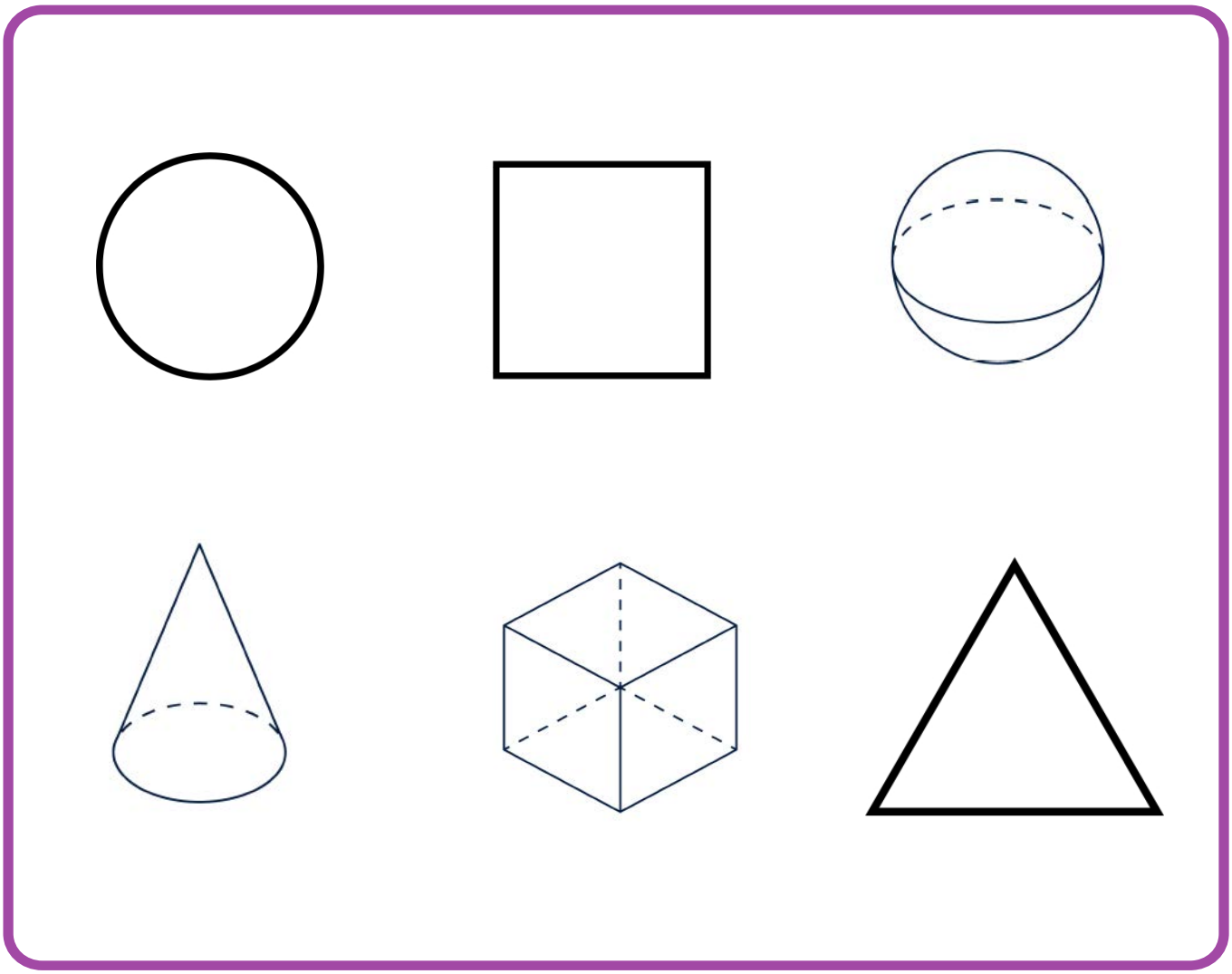

Circle all of the three-dimensional shapes.

CCSS: K.G.A.3

Copyright © 2018 MathDiscovery.com. All Rights Reserved.
Visit https://www.mathdiscovery for more worksheets.

Name: _____

Geometry

Compare Two- and Three- Dimensional Shapes

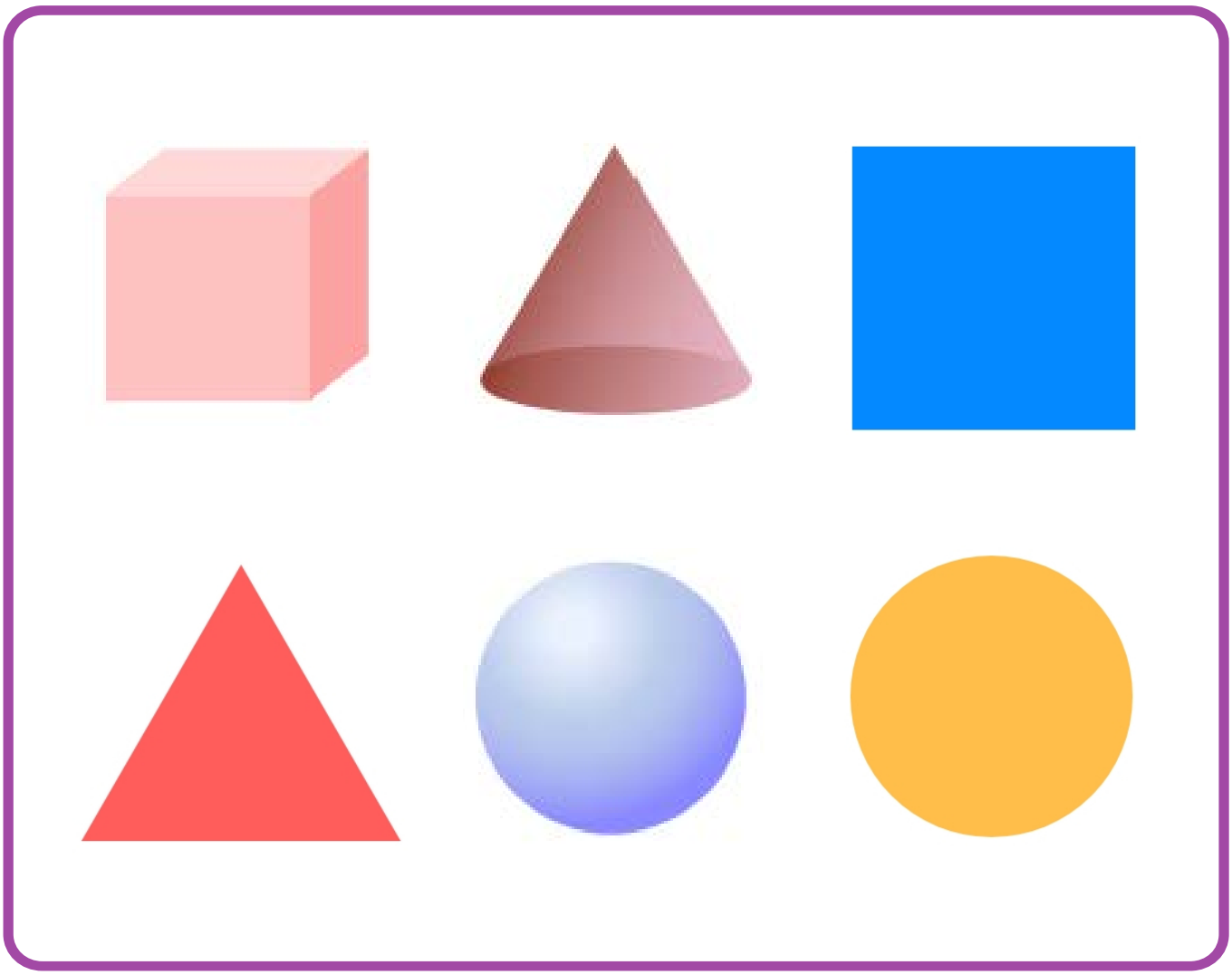

Circle all of the two-dimensional shapes.

MathDiscovery

CCSS: K.G.A.3

Copyright © 2018 MathDiscovery.com. All Rights Reserved.
Visit https://www.mathdiscovery for more worksheets.

Name: _____

Geometry

Compare Two- and Three-Dimensional Shapes

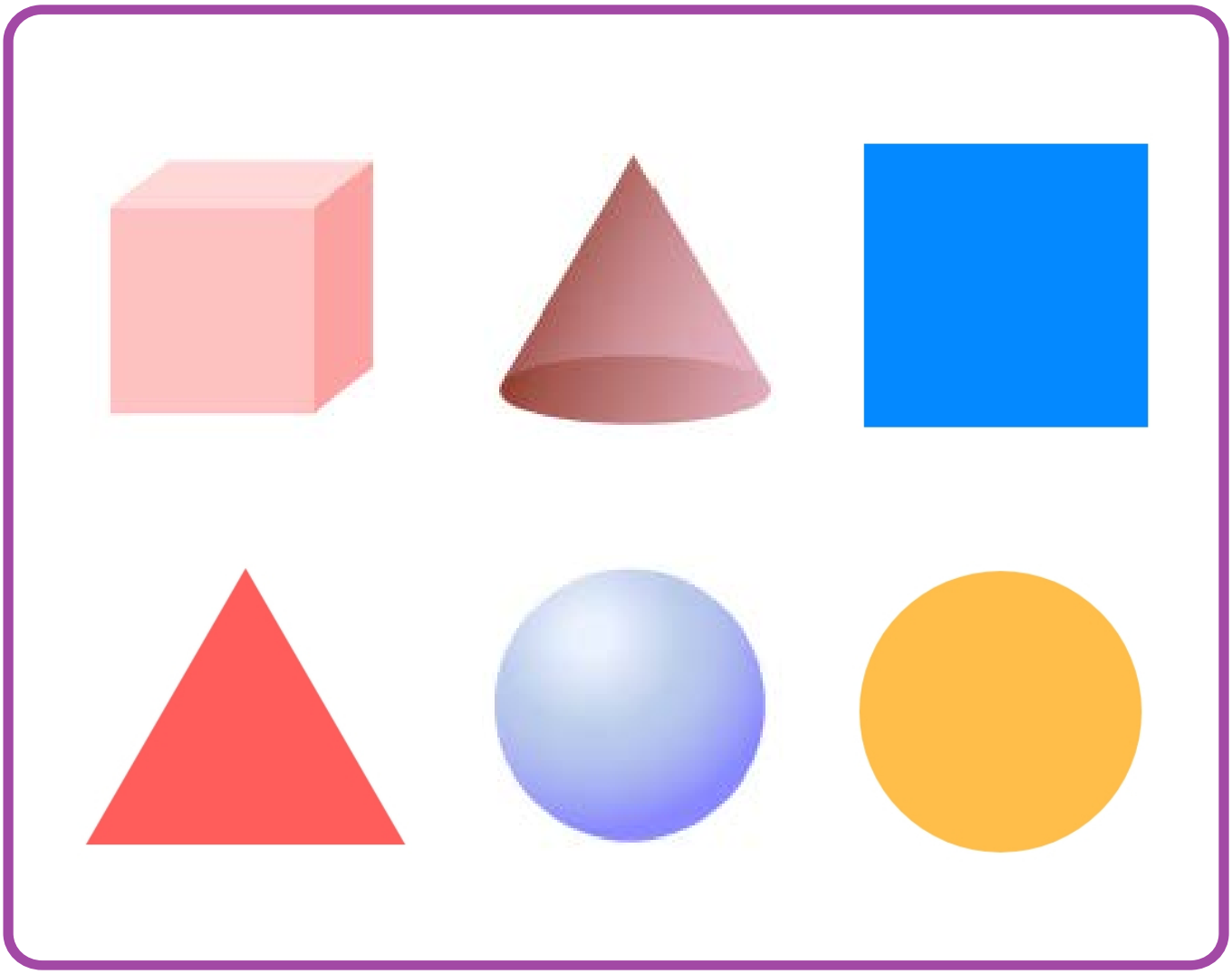

Circle all of the three-dimensional shapes.

CCSS: K.G.A.3

Copyright © 2018 MathDiscovery.com. All Rights Reserved.
Visit https://www.mathdiscovery for more worksheets.