Name: _____

Geometry

Compare Two-Dimensional Shapes

How many sides does each shape have?
Write your answer in the blank.

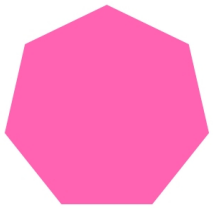	7 sides
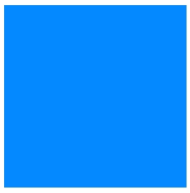	_____ sides
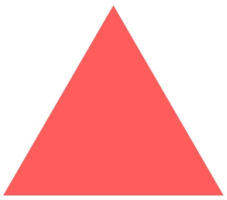	_____ sides
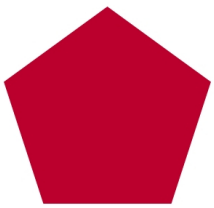	_____ sides
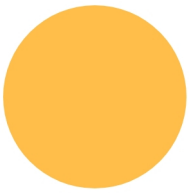	_____ sides

CCSS: K.G.B.4

Copyright © 2018 MathDiscovery.com. All Rights Reserved.
Visit https://www.mathdiscovery for more worksheets.

Name: _____

Geometry

Compare Two-Dimensional Shapes

How many sides does each shape have?
Write your answer on the blank below each shape.

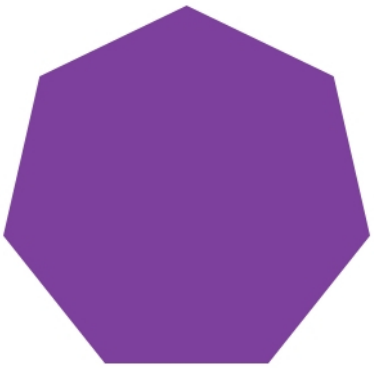

_____

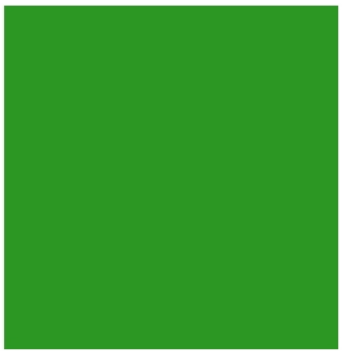

_____

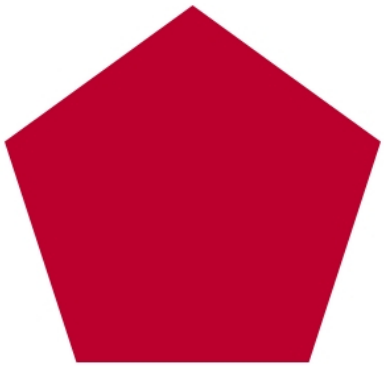

_____

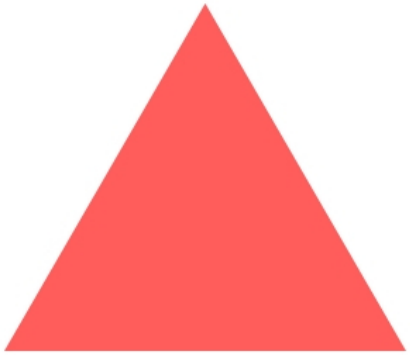

_____

Copyright © 2018 MathDiscovery.com. All Rights Reserved.
Visit https://www.mathdiscovery for more worksheets.

Name: _____

Geometry

Compare Two-Dimensional Shapes

How many sides does each shape have?
Write your answer in the blank.

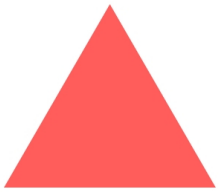	3 sides
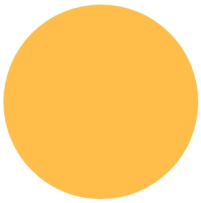	_____ sides
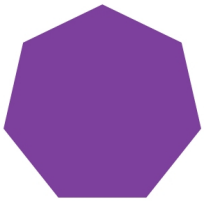	_____ sides
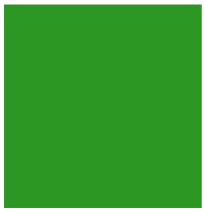	_____ sides
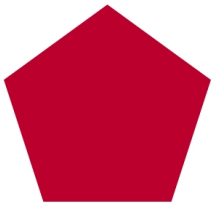	_____ sides

CCSS: K.G.B.4

Copyright © 2018 MathDiscovery.com. All Rights Reserved.
Visit https://www.mathdiscovery for more worksheets.