Name: _____

Geometry

Compare Two-Dimensional Shapes

How many corners does each shape have?
Write your answer in the blank.

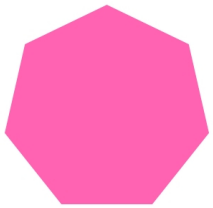	7 corners
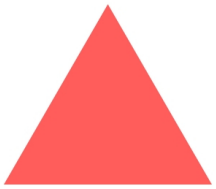	_____ corners
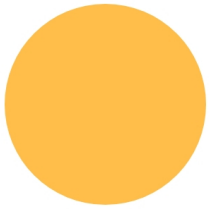	_____ corners
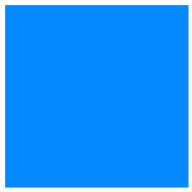	_____ corners
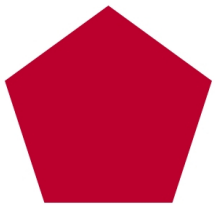	_____ corners

CCSS: K.G.B.4

Copyright © 2018 MathDiscovery.com. All Rights Reserved.
Visit https://www.mathdiscovery for more worksheets.

Name: _____

Geometry

Compare Two-Dimensional Shapes

How many corners does each shape have?
Write your answer on the blank below each shape.

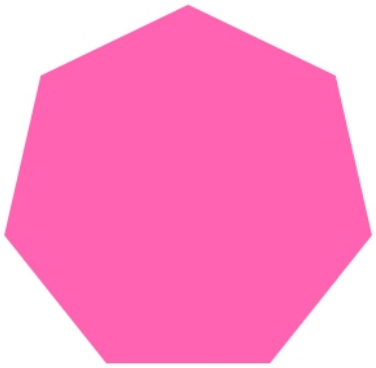

_____

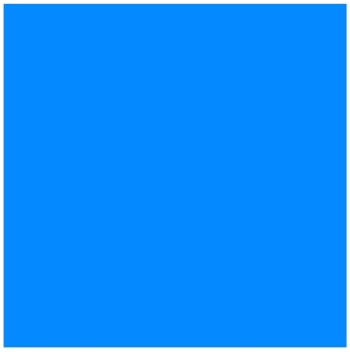

_____

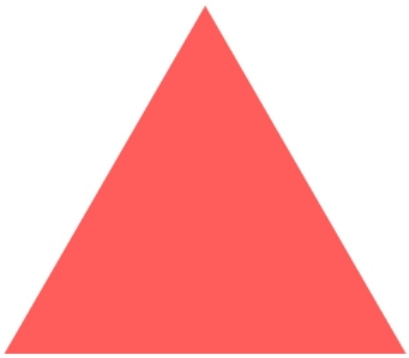

_____

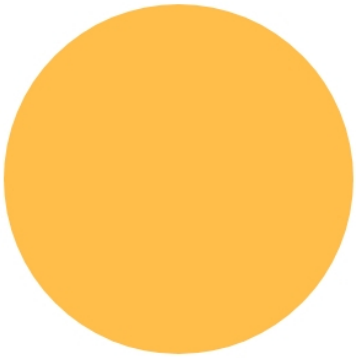

_____

CCSS: K.G.B.4

Copyright © 2018 MathDiscovery.com. All Rights Reserved.
Visit https://www.mathdiscovery for more worksheets.

Name: _____

Geometry

Compare Two-Dimensional Shapes

How many corners does each shape have?
Write your answer in the blank.

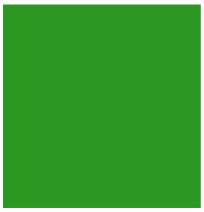	4 corners
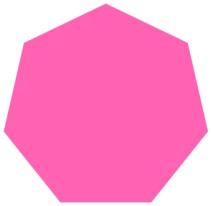	_____ corners
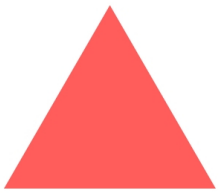	_____ corners
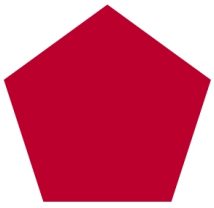	_____ corners
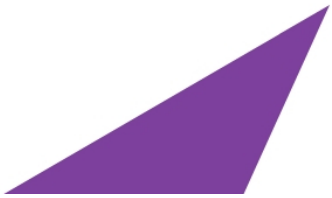	_____ corners

CCSS: K.G.B.4

Copyright © 2018 MathDiscovery.com. All Rights Reserved.
Visit https://www.mathdiscovery for more worksheets.