Name: _____

Numbers and Place Value

Count 10s and 1s with place-value blocks

Count the place-value blocks and write the equation in the blanks.

(example)

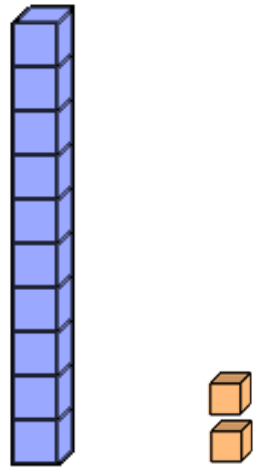

10 + 2 = 12

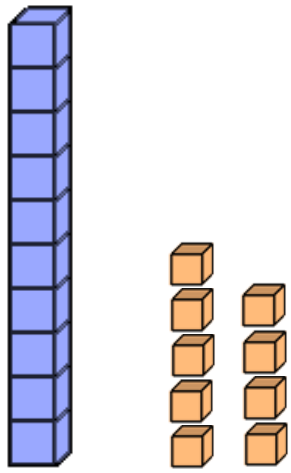

_____ + _____ = _____

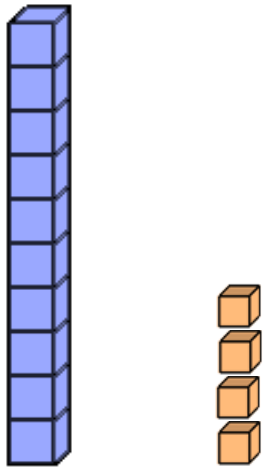

_____ + _____ = _____

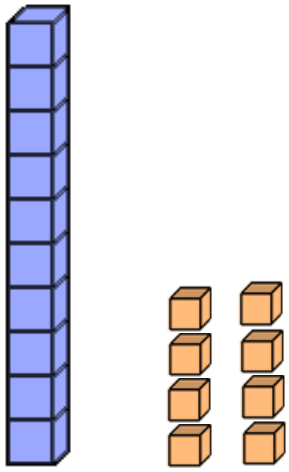

_____ + _____ = _____

MathDiscovery

CCSS: K.NBT.A.1

Copyright © 2018 MathDiscovery.com. All Rights Reserved.
Visit https://www.mathdiscovery for more worksheets.

Name: _____

Numbers and Place Value

Count 10s and 1s with place-value blocks

Count the place-value blocks and write the equation in the blanks.

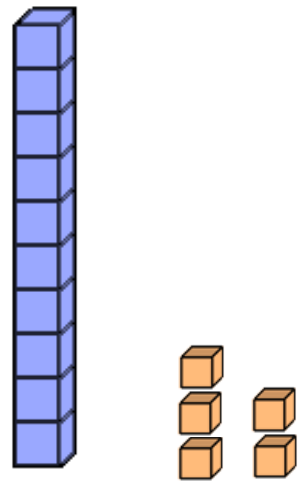

_____ + _____ = _____

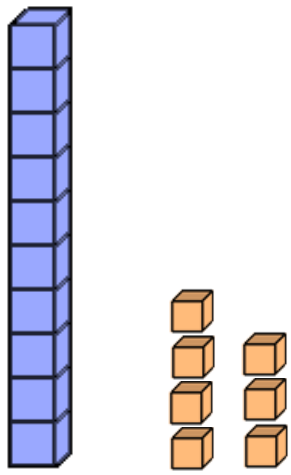

_____ + _____ = _____

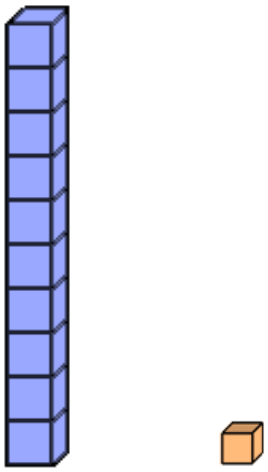

_____ + _____ = _____

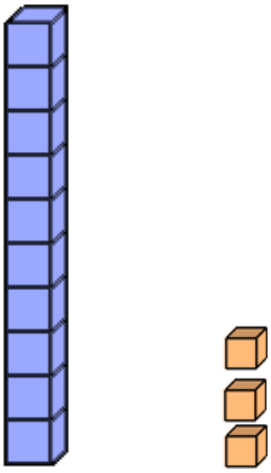

_____ + _____ = _____

MathDiscovery

CCSS: K.NBT.A.1

Copyright © 2018 MathDiscovery.com. All Rights Reserved.
Visit https://www.mathdiscovery for more worksheets.

Name: _____

Numbers and Place Value

Count 10s and 1s with place-value blocks

Count the place-value blocks and write the equation in the blanks.

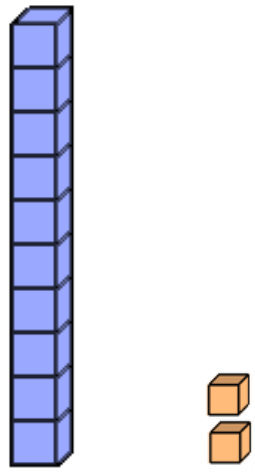

_____ + _____ = _____

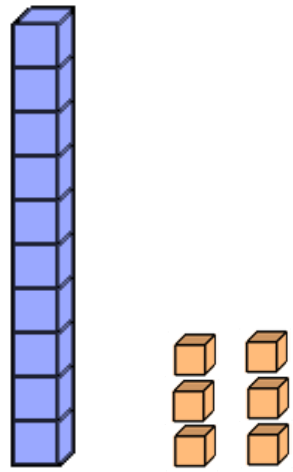

_____ + _____ = _____

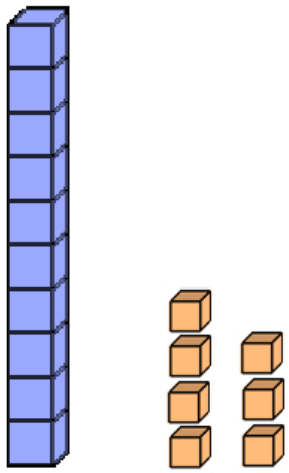

_____ + _____ = _____

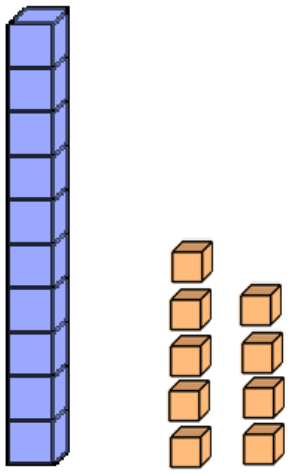

_____ + _____ = _____

CCSS: K.NBT.A.1

Copyright © 2018 MathDiscovery.com. All Rights Reserved.
Visit https://www.mathdiscovery for more worksheets.

Name: _____

Numbers and Place Value

Count 10s and 1s with place-value blocks

Count the place-value blocks and write the equation in the blanks.

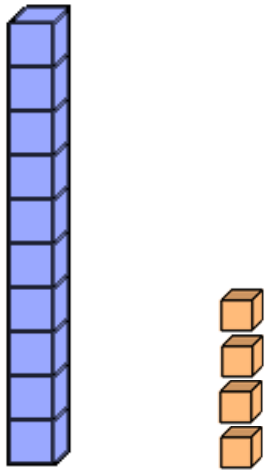

_____ + _____ = _____

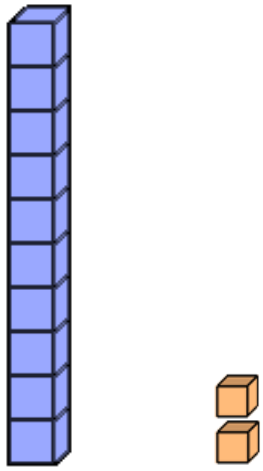

_____ + _____ = _____

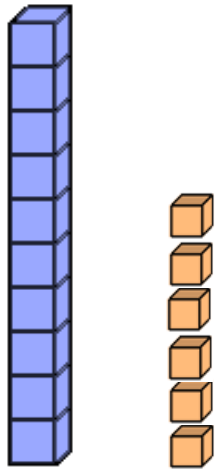

_____ + _____ = _____

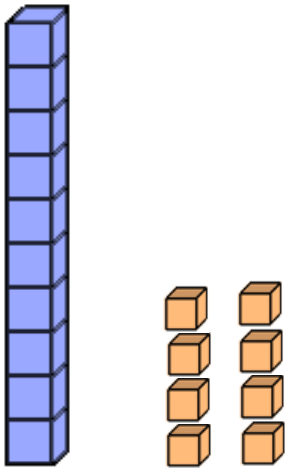

_____ + _____ = _____

MathDiscovery

CCSS: K.NBT.A.1

Copyright © 2018 MathDiscovery.com. All Rights Reserved.
Visit https://www.mathdiscovery for more worksheets.

Name: _____

Numbers and Place Value

Count 10s and 1s with place-value blocks

Count the place-value blocks and write the equation in the blanks.

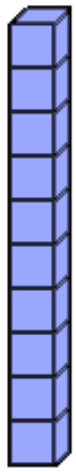
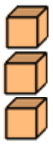

_____ + _____ = _____

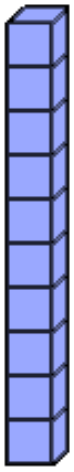
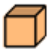

_____ + _____ = _____

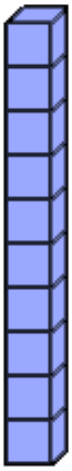
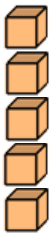

_____ + _____ = _____

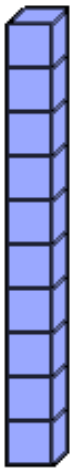
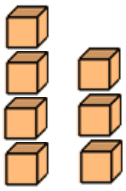

_____ + _____ = _____

MathDiscovery

CCSS: K.NBT.A.1

Copyright © 2018 MathDiscovery.com. All Rights Reserved.
Visit https://www.mathdiscovery for more worksheets.

Name: _____

Numbers and Place Value

Count 10s and 1s with place-value blocks

Count the place-value blocks and write the equation in the blanks.

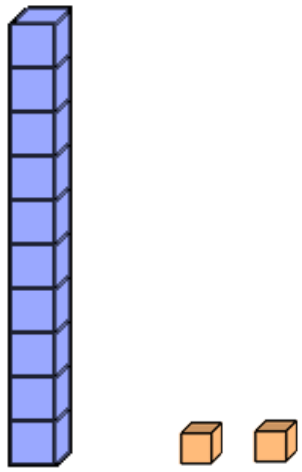

_____ + _____ = _____

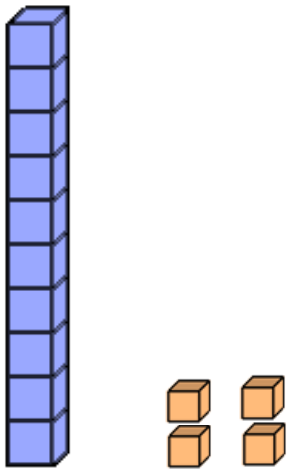

_____ + _____ = _____

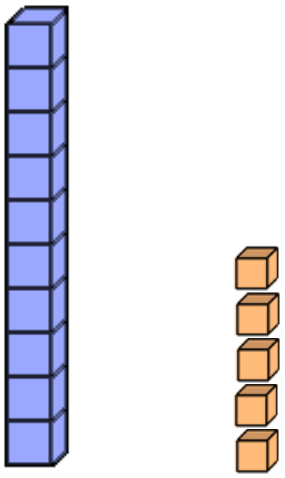

_____ + _____ = _____

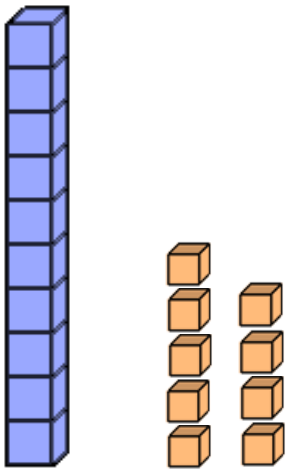

_____ + _____ = _____

CCSS: K.NBT.A.1

Copyright © 2018 MathDiscovery.com. All Rights Reserved.
Visit https://www.mathdiscovery for more worksheets.