Name: _____

COUNTING

Read and Write Numbers 1-10

Count the number of objects and write your answer in the blank.

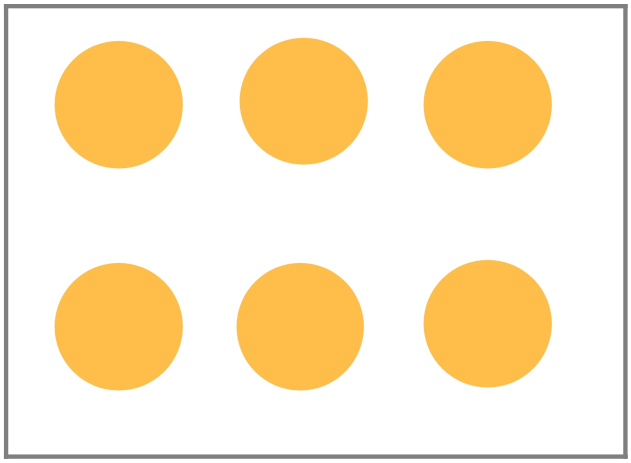

How many? _____

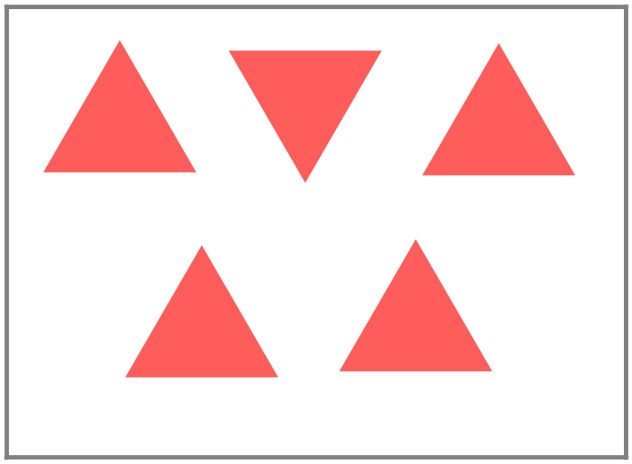

How many? _____

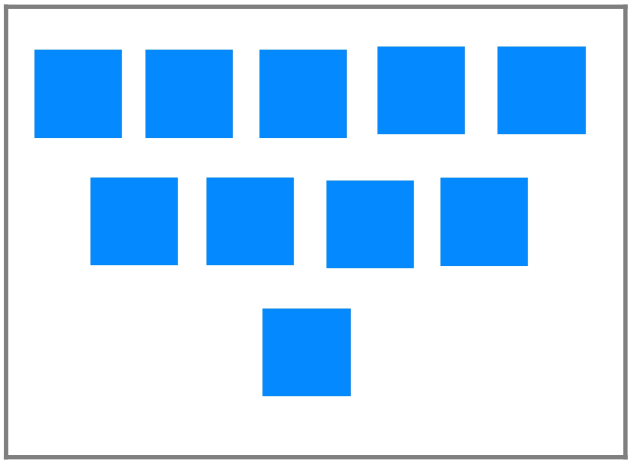

How many? _____

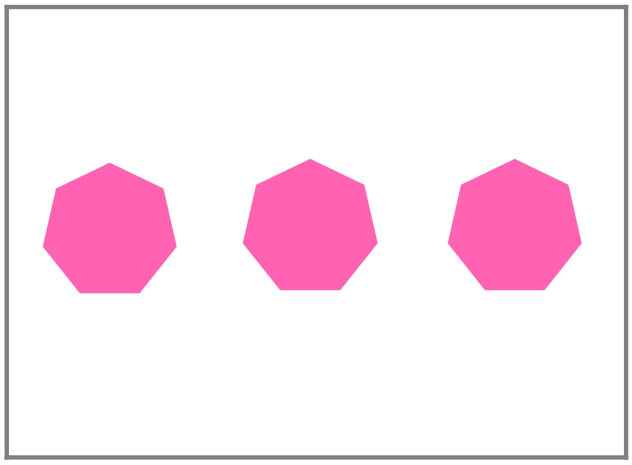

How many? _____

CCSS: 1.NBT.A.1

MathDiscovery

© 2018 MathDiscovery.com. All Rights Reserved
More worksheets at https://www.mathdiscovery.com

Name: _____

COUNTING

Read and Write Numbers 1-10

Count the number of objects and write your answer in the blank.

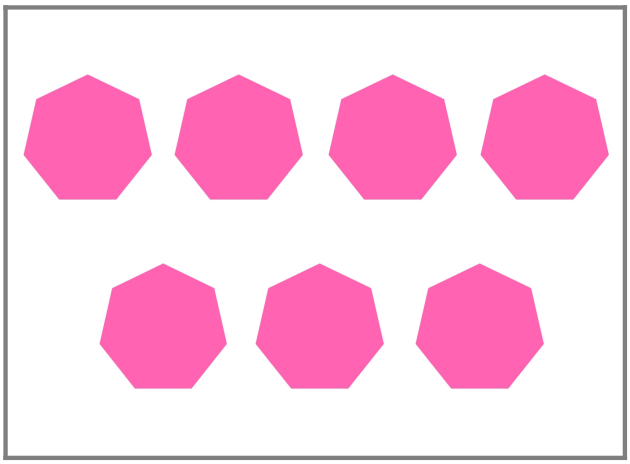

How many? _____

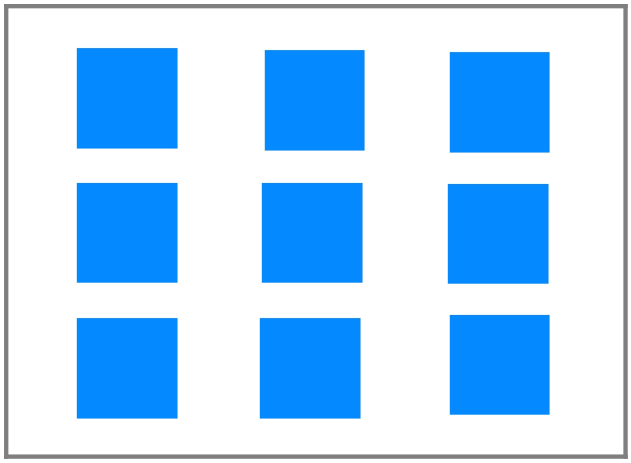

How many? _____

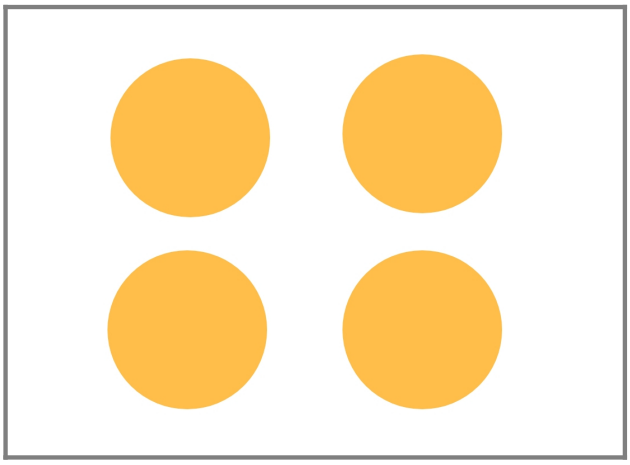

How many? _____

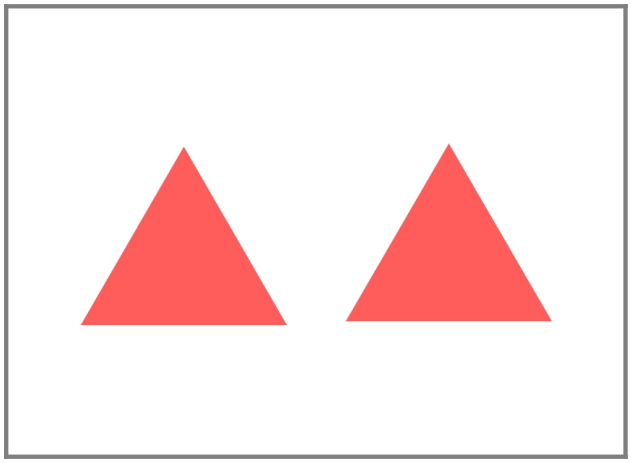

How many? _____

CCSS: 1.NBT.A.1

MathDiscovery

© 2018 MathDiscovery.com. All Rights Reserved
More worksheets at https://www.mathdiscovery.com

Name: _____

COUNTING

Read and Write Numbers 1-10

Count the number of objects and write your answer in the blank.

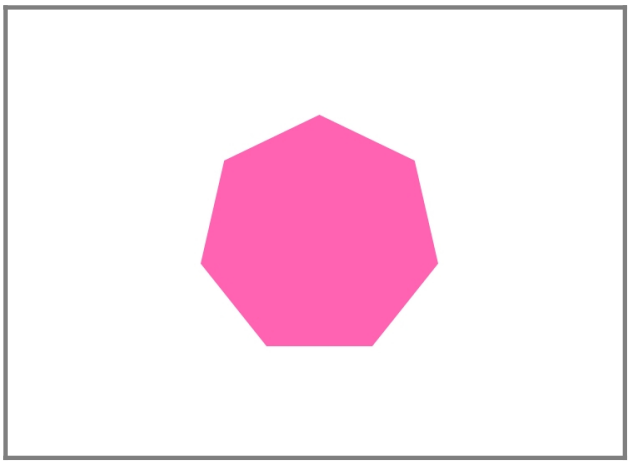

How many? _____

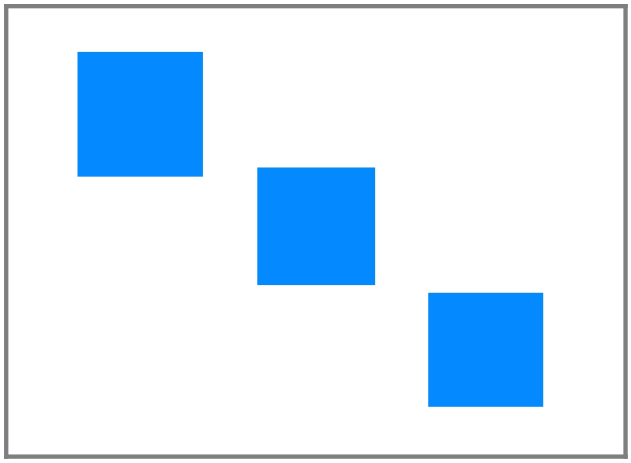

How many? _____

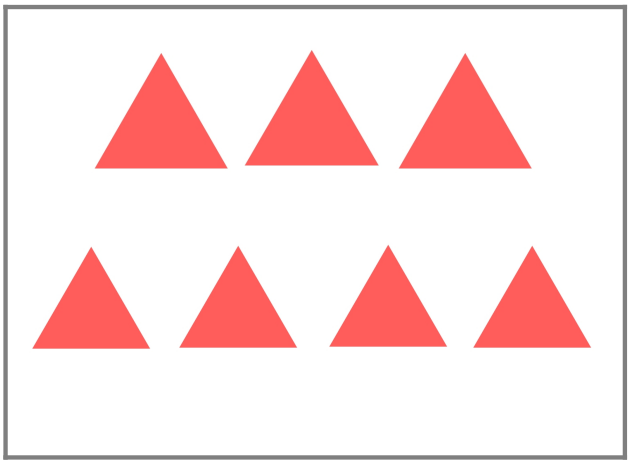

How many? _____

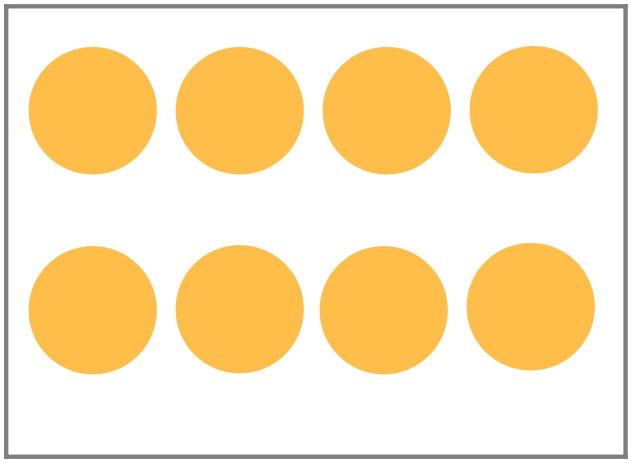

How many? _____

CCSS: 1.NBT.A.1

MathDiscovery

© 2018 MathDiscovery.com. All Rights Reserved
More worksheets at https://www.mathdiscovery.com