Name: _____

COUNTING

Count 1 - 10 Using Objects

Count the number of items in the boxes below. Write your answer in the blank.

How Many? _____

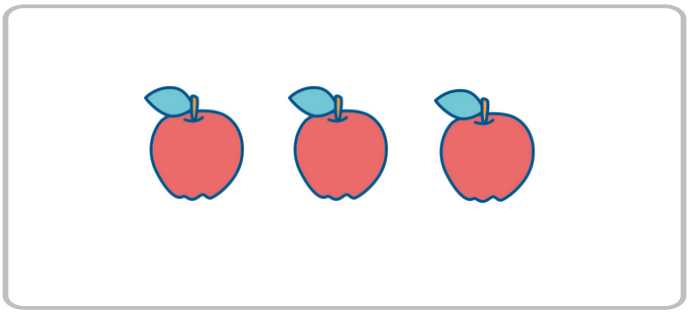

How Many? _____

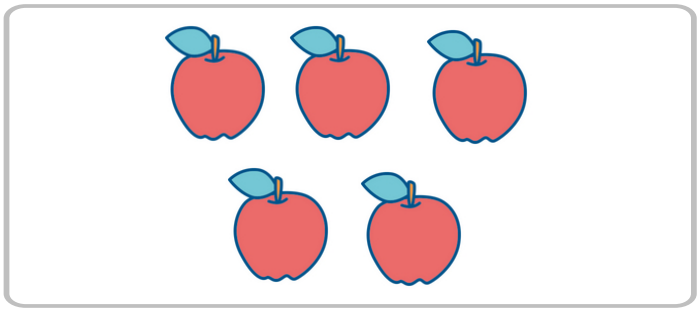

How Many? _____

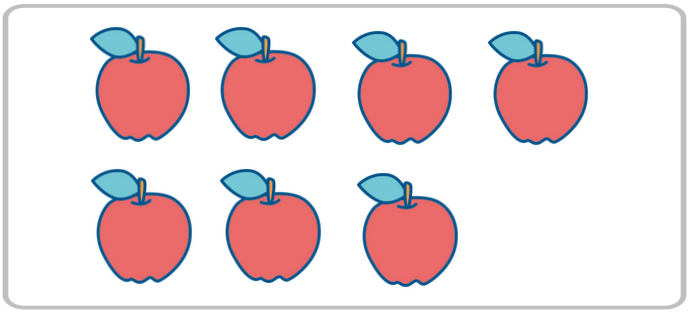

How Many? _____

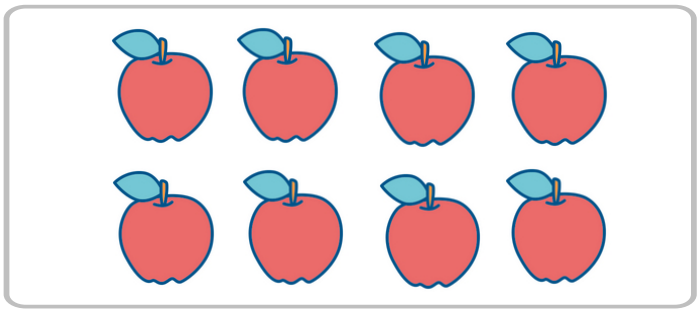

How Many? _____

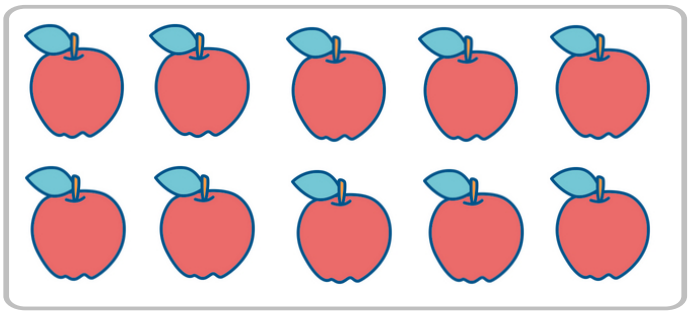

How Many? _____

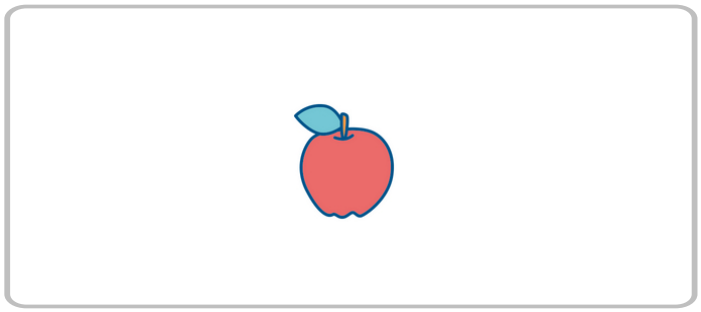

CCSS: 1.NBT.A.1

MathDiscovery

© 2018 MathDiscovery.com. All Rights Reserved
More worksheets at https://www.mathdiscovery.com

Name: _____

COUNTING

Count 1 - 10 Using Objects

Count the number of items in the boxes below. Write your answer in the blank.

How Many? _____

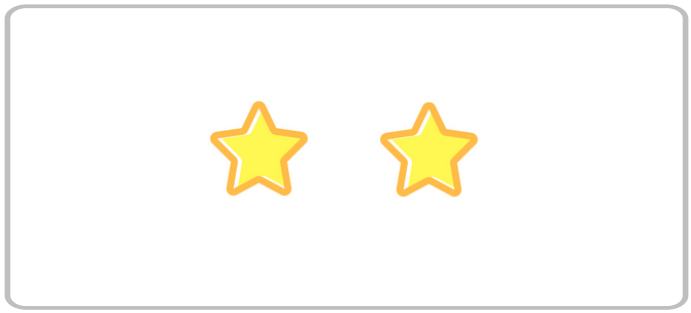

How Many? _____

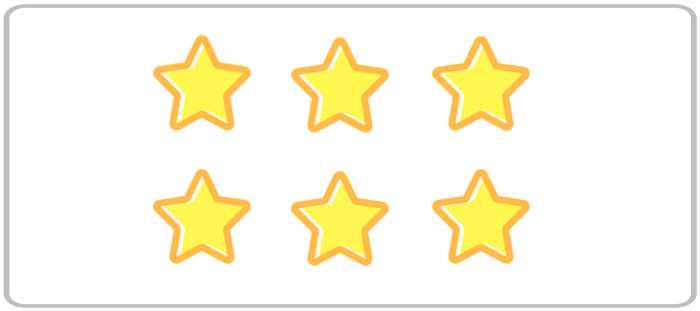

How Many? _____

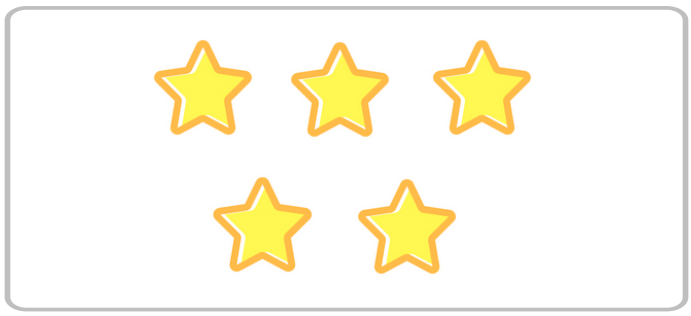

How Many? _____

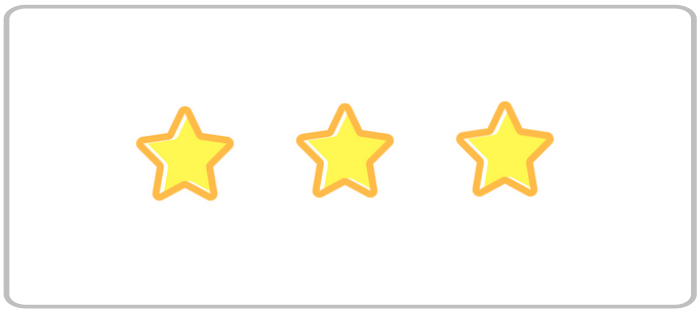

How Many? _____

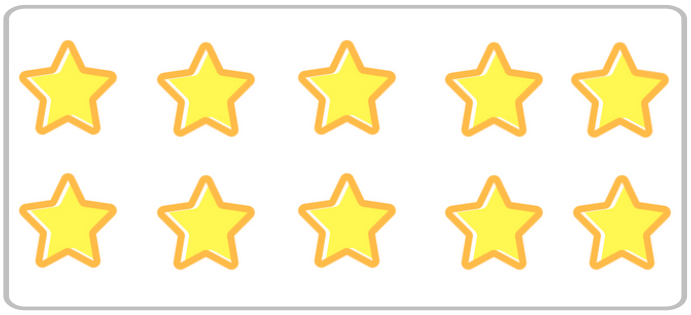

How Many? _____

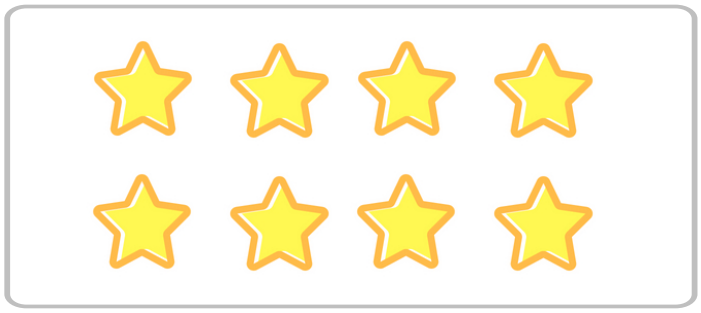

CCSS: 1.NBT.A.1

MathDiscovery

© 2018 MathDiscovery.com. All Rights Reserved
More worksheets at https://www.mathdiscovery.com

Name: _____

COUNTING

Count 1 - 10 Using Objects

Count the number of items in the boxes below. Write your answer in the blank.

How Many? _____

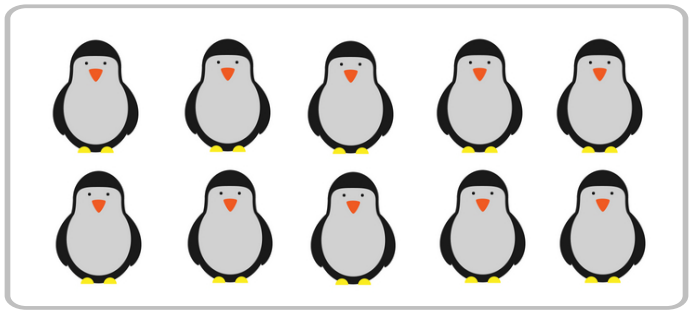

How Many? _____

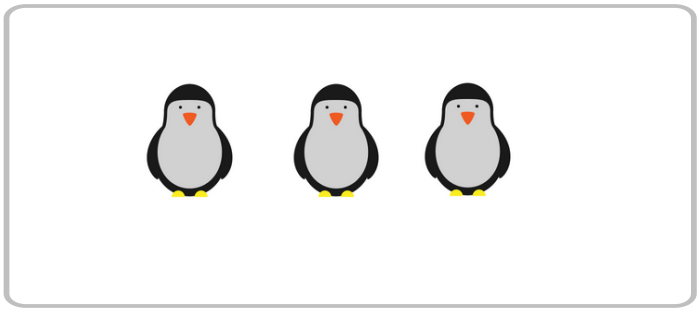

How Many? _____

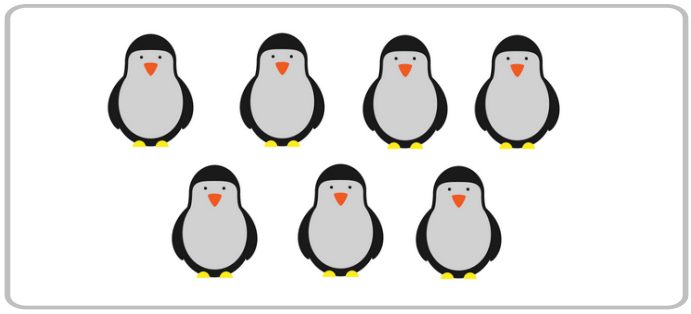

How Many? _____

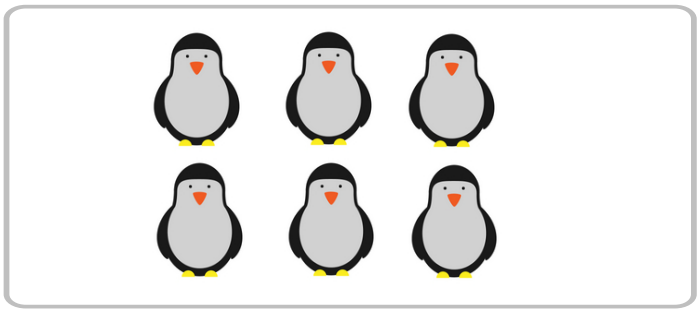

How Many? _____

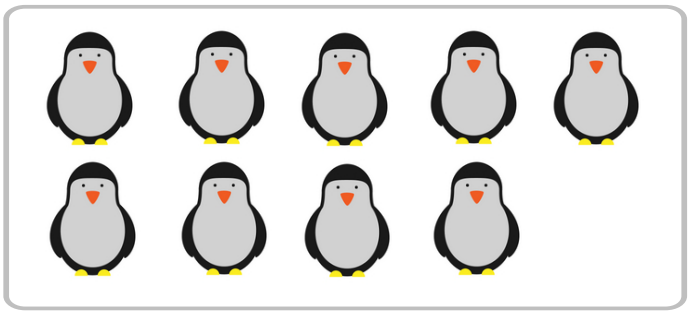

How Many? _____

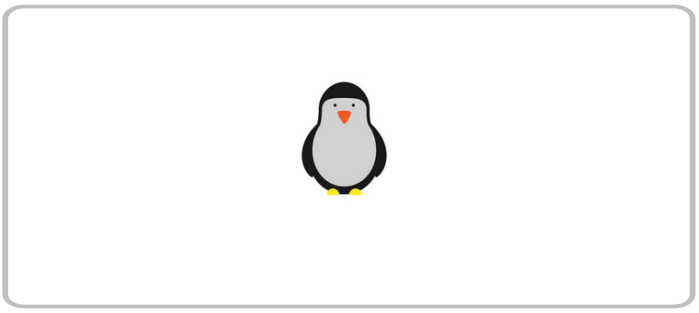

CCSS: 1.NBT.A.1

MathDiscovery

Copyright © 2018 MathDiscovery.com. All Rights Reserved.
Visit https://www.mathdiscovery for more worksheets.