Name: _____

GEOMETRY

Divide a Rectangle into Equal Parts

Look at the given number of rows and columns for each problem and draw the correct number of lines in the rectangles.

Divide this rectangle into 3 columns and 3 rows.

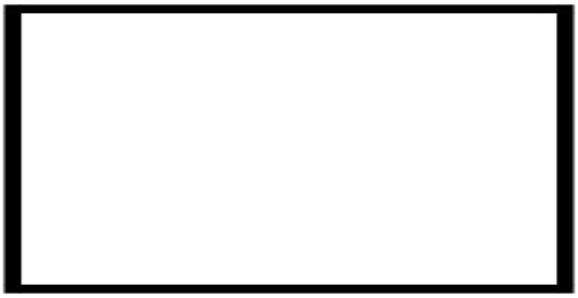

Divide this rectangle into 6 columns and 5 rows.

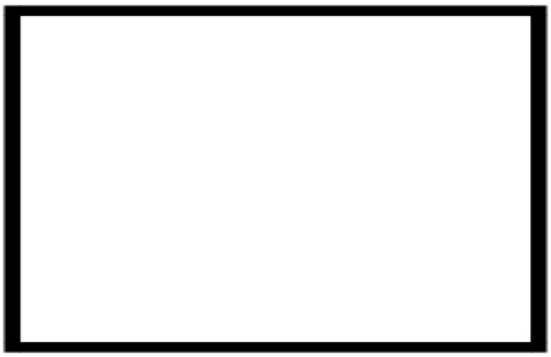

Divide this rectangle into 10 columns and 2 rows.

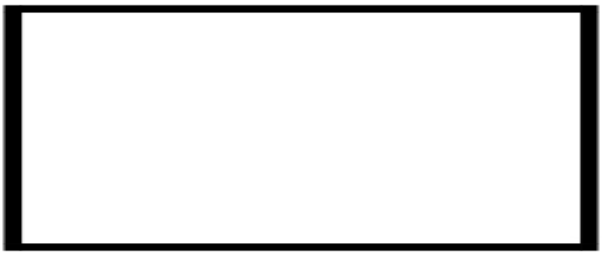

CCSS: 2.G.A.2

MathDiscovery

© 2018 MathDiscovery.com. All Rights Reserved
More worksheets at https://www.mathdiscovery.com

Name: _____

GEOMETRY

Divide a Rectangle into Equal Parts

Look at the given number of rows and columns for each problem and draw the correct number of lines in the rectangles.

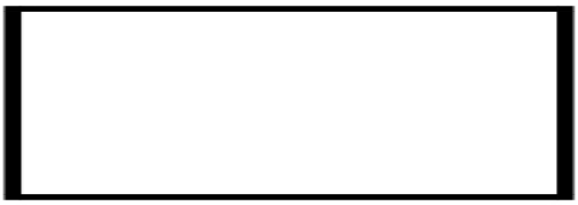

Divide this rectangle into 10 columns and 2 rows.

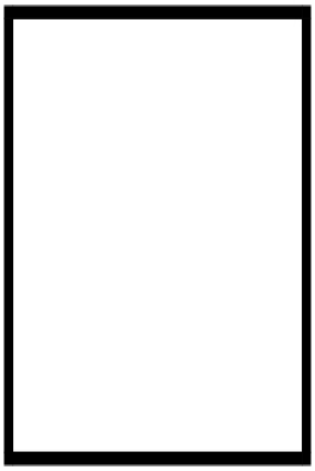

Divide this rectangle into 3 columns and 6 rows.

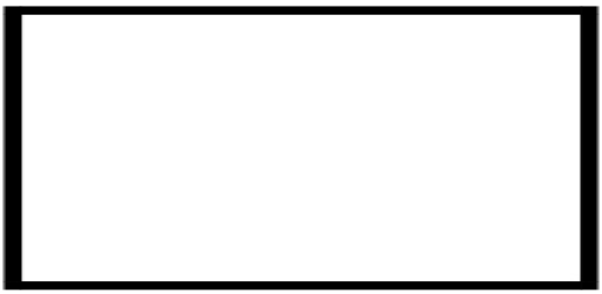

Divide this rectangle into 8 columns and 4 rows.

CCSS: 2.G.A.2

MathDiscovery

© 2018 MathDiscovery.com. All Rights Reserved
More worksheets at https://www.mathdiscovery.com