Name: _____

ADDITION

Adding to Represent Actions

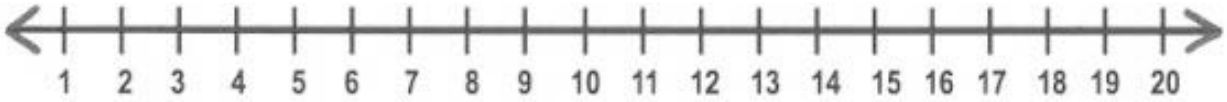

Use the number line and count on to add.

1. 7 + 2 = _____
2. 3 + 3 = _____
3. 4 + 1 = _____
4. 8 + 5 = _____
5. 2 + 2 = _____
6. 5 + 4 = _____
7. 9 + 3 = _____
8. 7 + 1 = _____
9. 6 + 5 = _____
10. 2 + 1 = _____

CCSS: 1.OA.C.5, 1.OA.C.6

MathDiscovery

© 2018 MathDiscovery.com. All Rights Reserved
More worksheets at https://www.mathdiscovery.com

Name: _____

ADDITION

Sums Less Than or Equal to 10

Add the objects on each line below and write your answer in the blank.

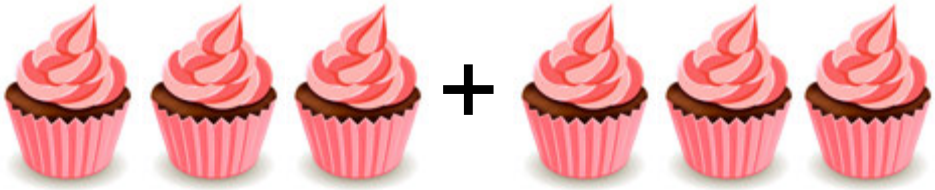

= ☐

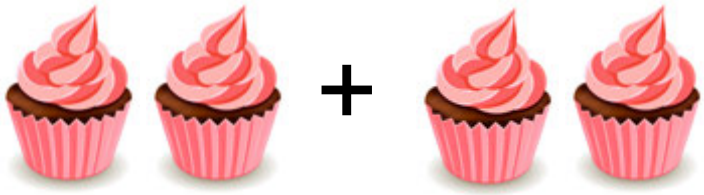

= ☐

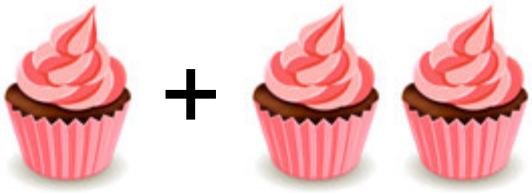

= ☐

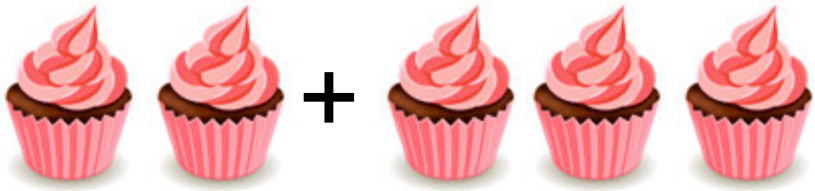

= ☐

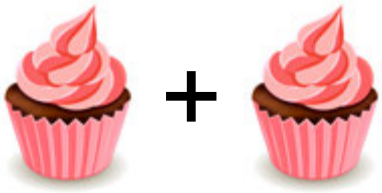

= ☐

CCSS: 1.OA.C.6

MathDiscovery

© 2018 MathDiscovery.com. All Rights Reserved
More worksheets at https://www.mathdiscovery.com

Name: _____

TELLING TIME

Tell time to the hour

Write the time in the blank below the clock.

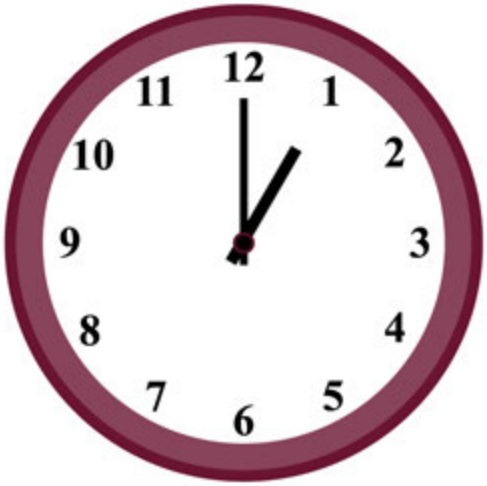

_____

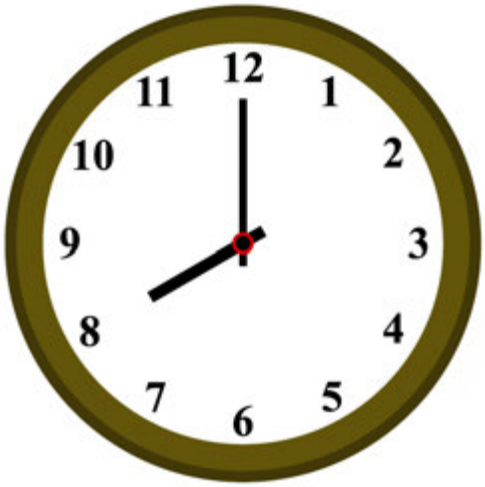

_____

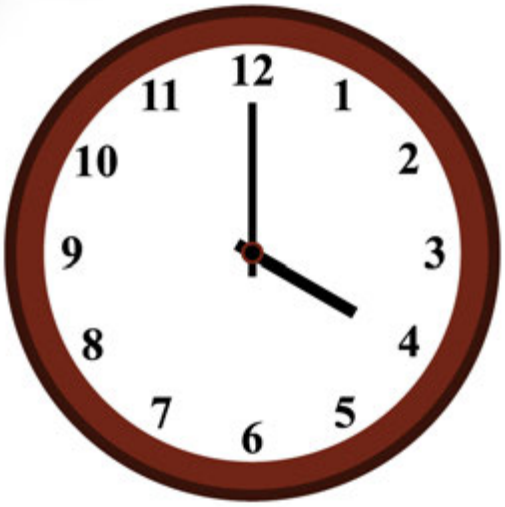

_____

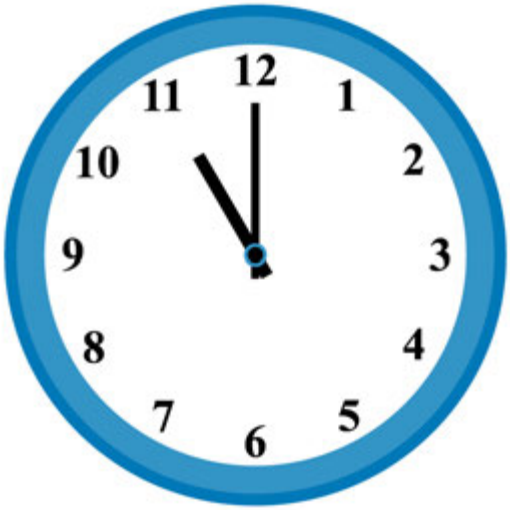

_____

CCSS: 1.MD.B.3

MathDiscovery

Copyright © 2018 MathDiscovery.com. All Rights Reserved.
Visit https://www.mathdiscovery for more worksheets.

Name: _____

TELLING TIME

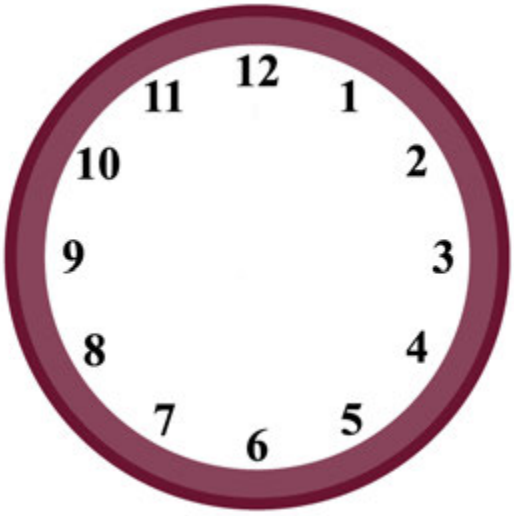

Draw the time on the clock face (whole hours)

2:00

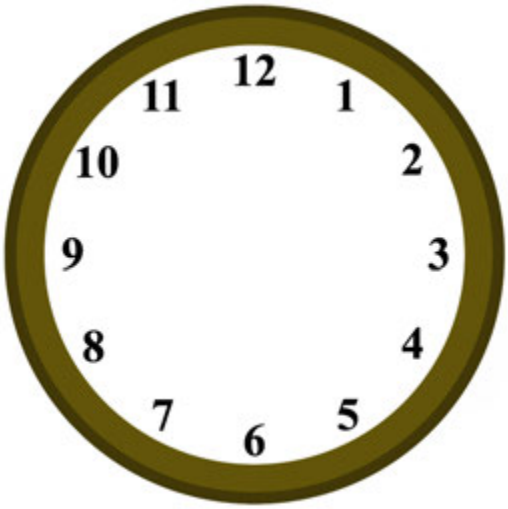

4:00

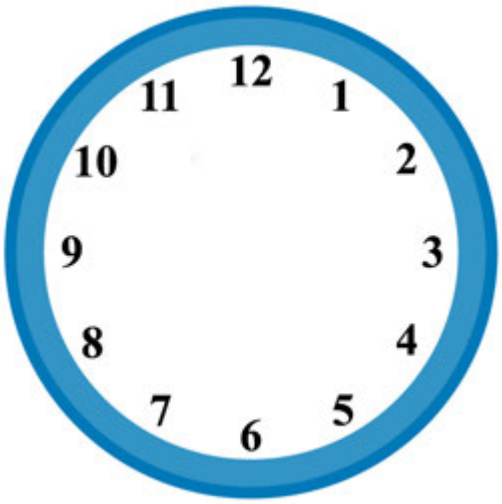

7:00

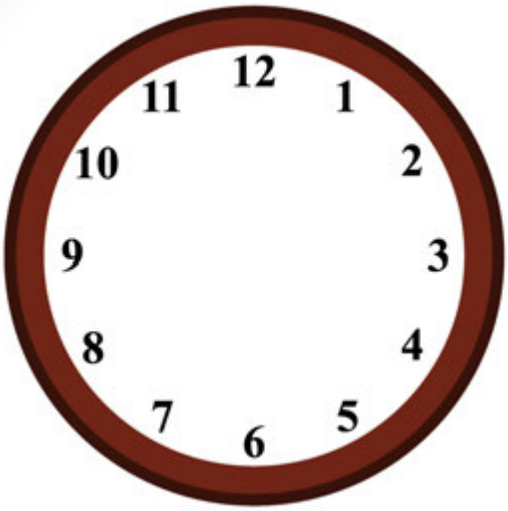

11:00

CCSS: 1.MD.B.3

MathDiscovery

Copyright © 2018 MathDiscovery.com. All Rights Reserved.
Visit https://www.mathdiscovery for more worksheets.

Name: _____

COUNTING

Count 1 - 10 Using Objects

Count the number of items in the boxes below. Write your answer in the blank.

How Many? _____

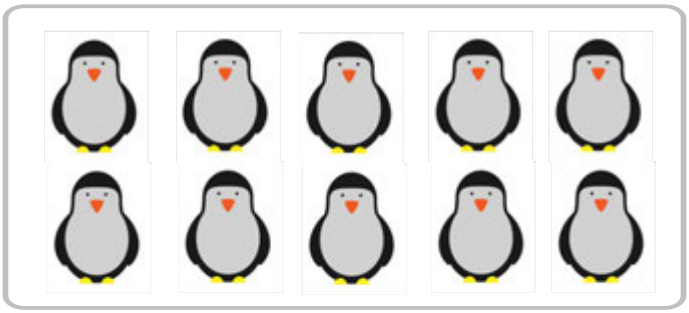

How Many? _____

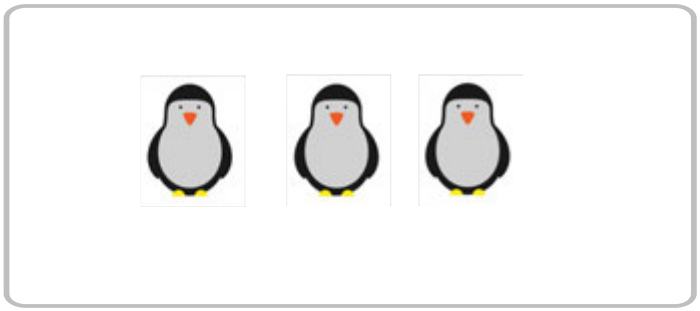

How Many? _____

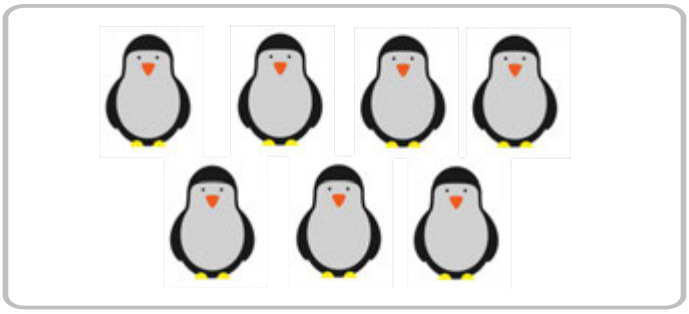

How Many? _____

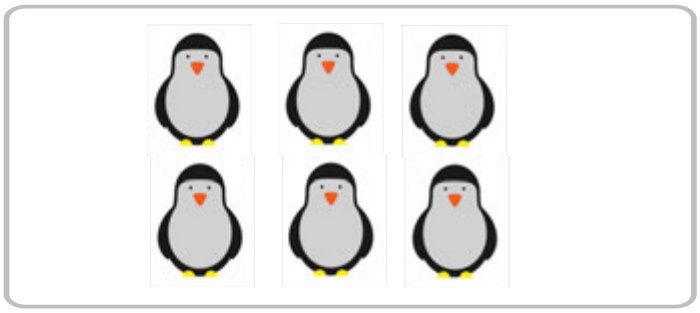

How Many? _____

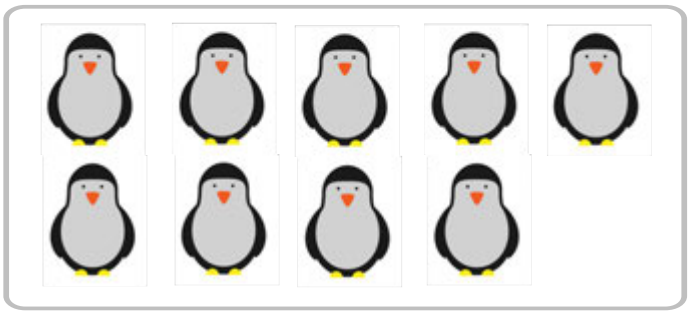

How Many? _____

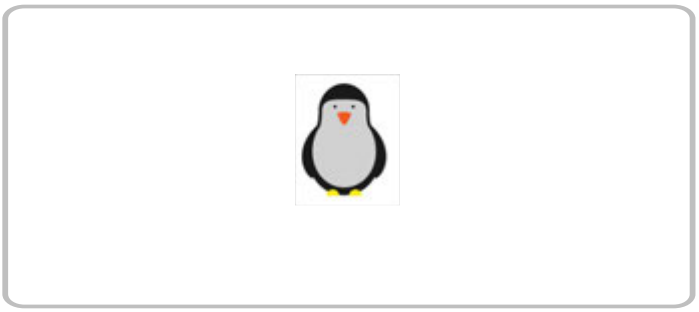

CCSS: 1.NBT.A.1

MathDiscovery

Copyright © 2018 MathDiscovery.com. All Rights Reserved.
Visit https://www.mathdiscovery for more worksheets.

Name: _____

COUNTING

Count 1 - 20 Using Objects

Count the number of items in the boxes below. Write your answer in the blank.

How Many? _____

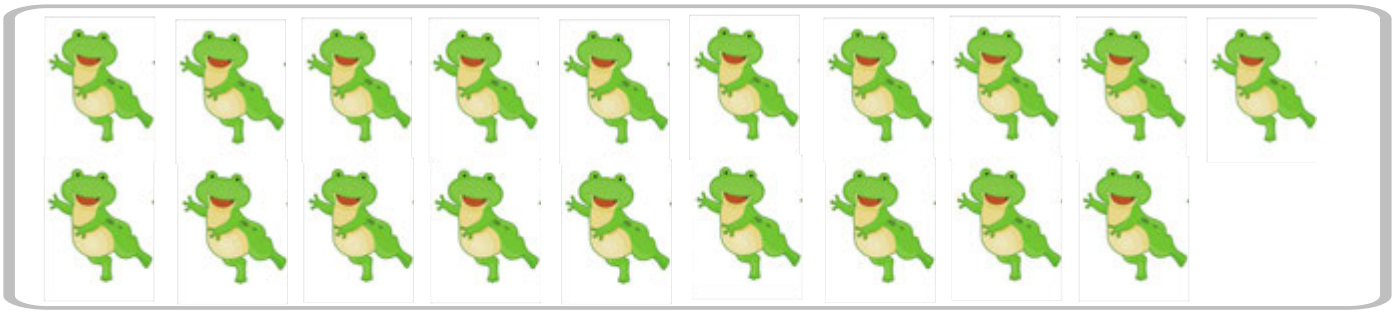

How Many? _____

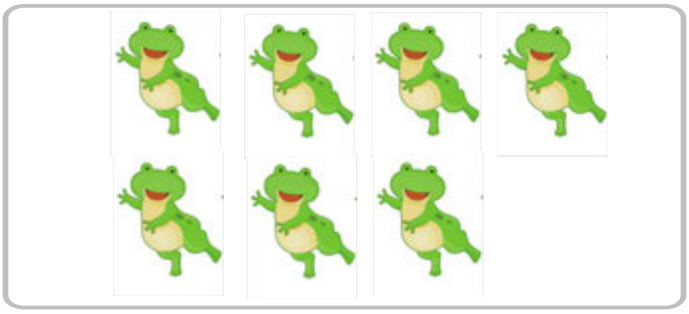

How Many? _____

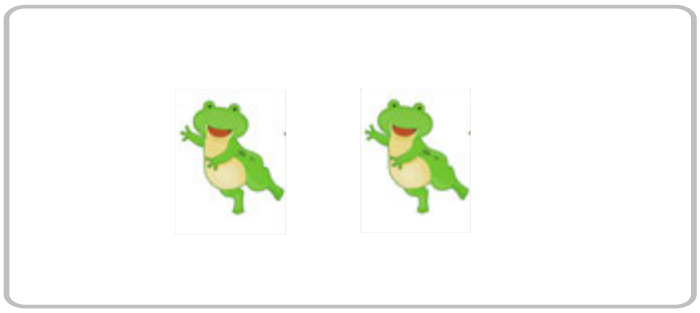

How Many? _____

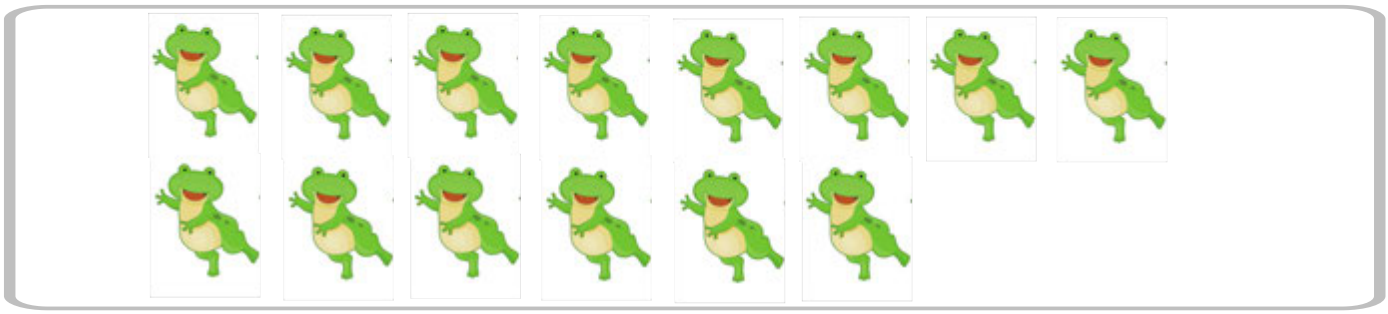

CCSS: 1.NBT.A.1

MathDiscovery

Copyright © 2018 MathDiscovery.com. All Rights Reserved.
Visit https://www.mathdiscovery for more worksheets.

Name: _____

COUNTING

Count 1 - 20 Using Objects

Count the number of items in the boxes below. Write your answer in the blank.

How Many? _____

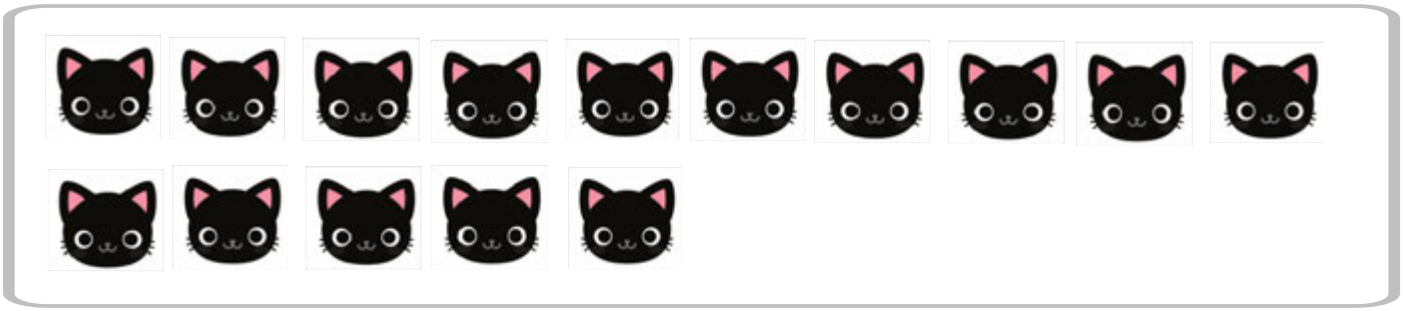

How Many? _____

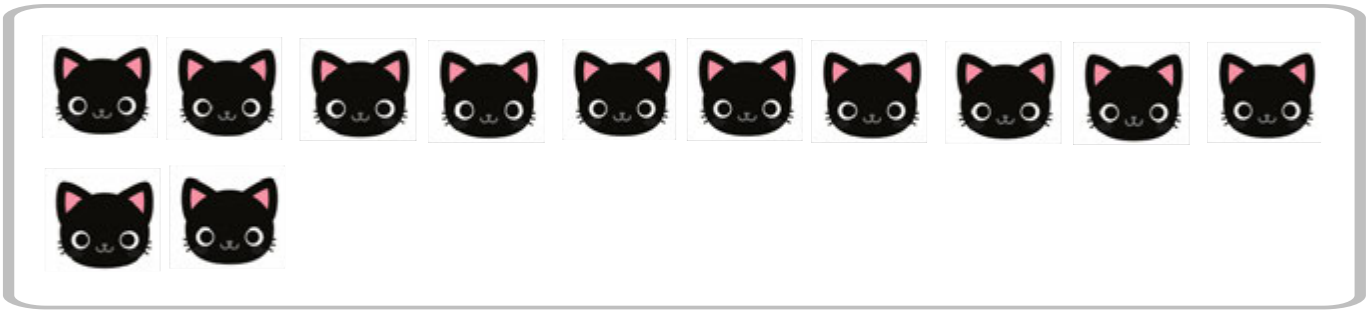

How Many? _____

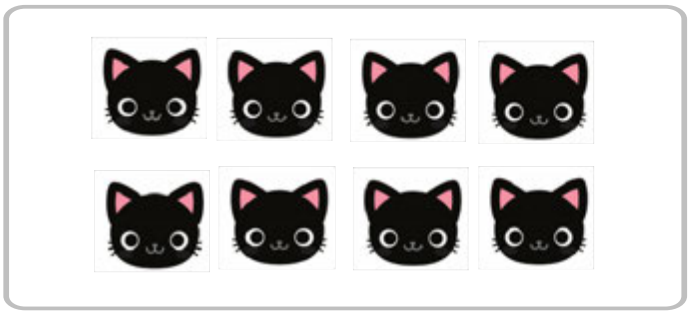

How Many? _____

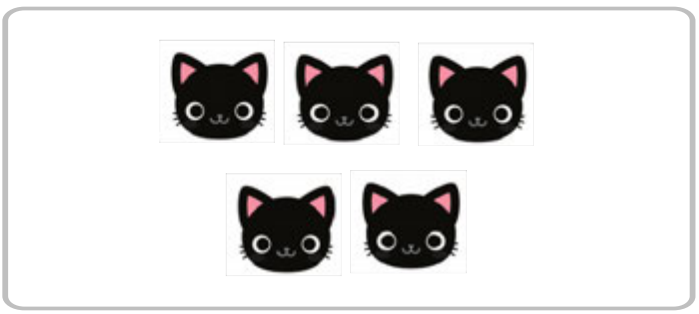

CCSS: 1.NBT.A.1

MathDiscovery

Copyright © 2018 MathDiscovery.com. All Rights Reserved.
Visit https://www.mathdiscovery for more worksheets.

Name: _____

COUNTING

Read and Write Numbers 1-10

Count the number of objects and write your answer in the blank.

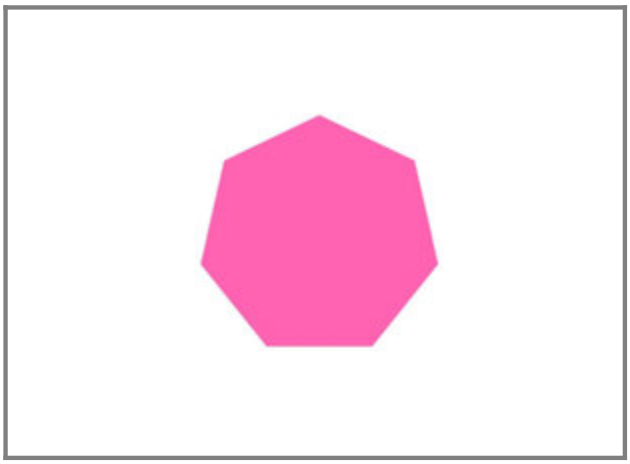

How many? _____

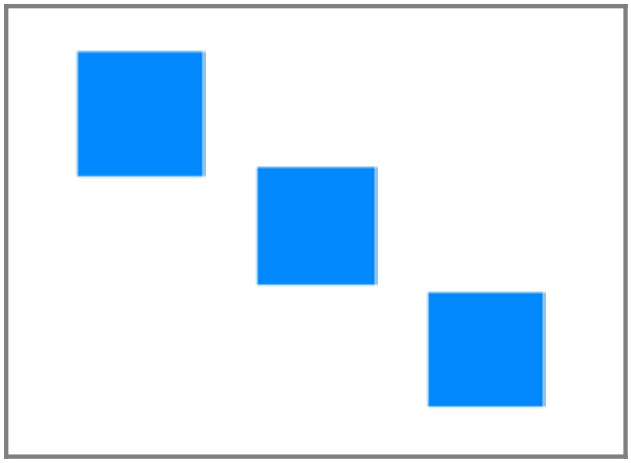

How many? _____

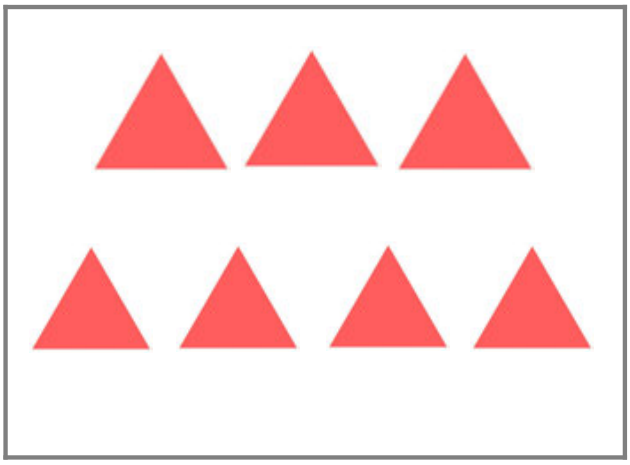

How many? _____

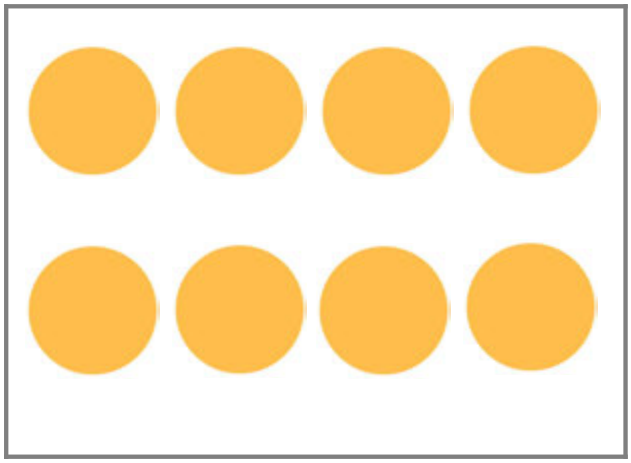

How many? _____

CCSS: 1.NBT.A.1

MathDiscovery

© 2018 MathDiscovery.com. All Rights Reserved
More worksheets at https://www.mathdiscovery.com

Name: _____

COUNTING

Read and Write Numbers 1-20

Count the number of objects and write your answer in the blank.

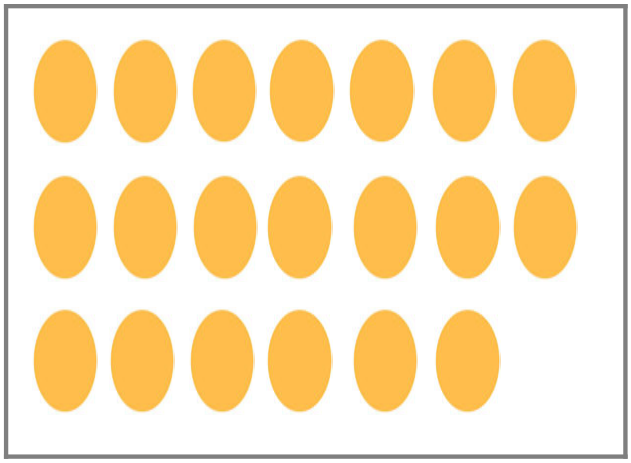

How many? _____

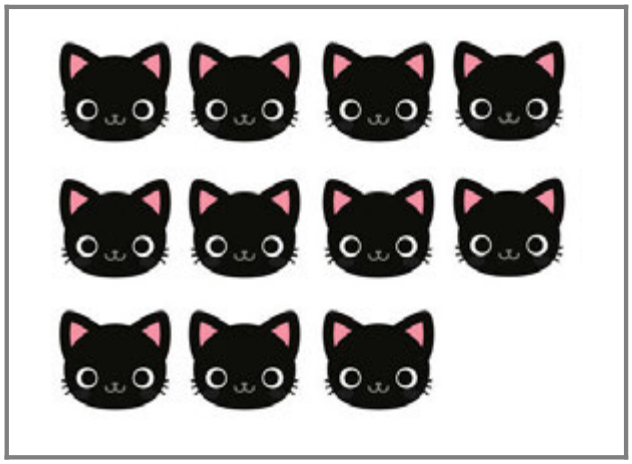

How many? _____

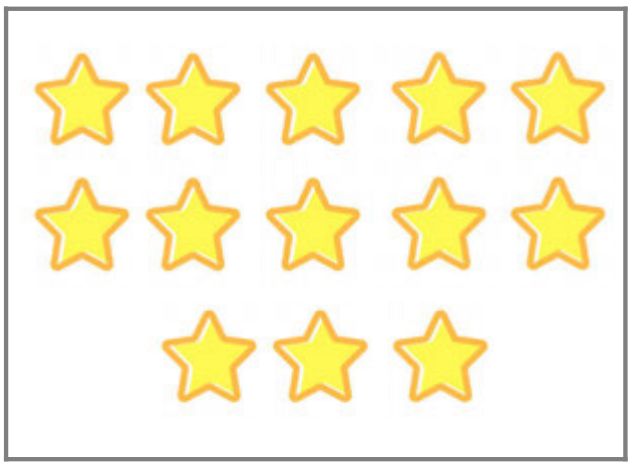

How many? _____

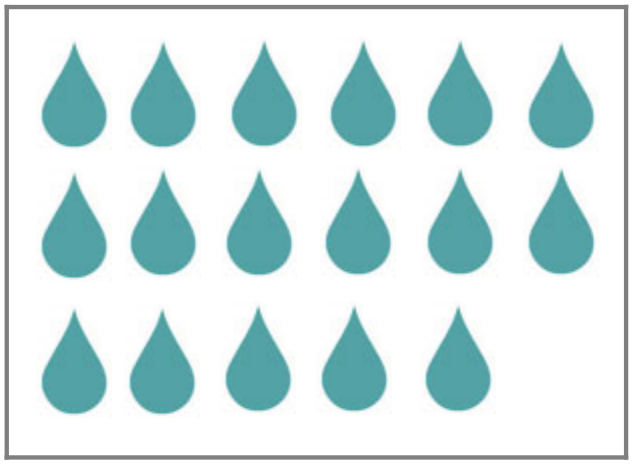

How many? _____

CCSS: 1.NBT.A.1

MathDiscovery

© 2018 MathDiscovery.com. All Rights Reserved
More worksheets at https://www.mathdiscovery.com

Name: _____

COUNTING

Read and Write Numbers 1-20

Count the number of objects and write your answer in the blank.

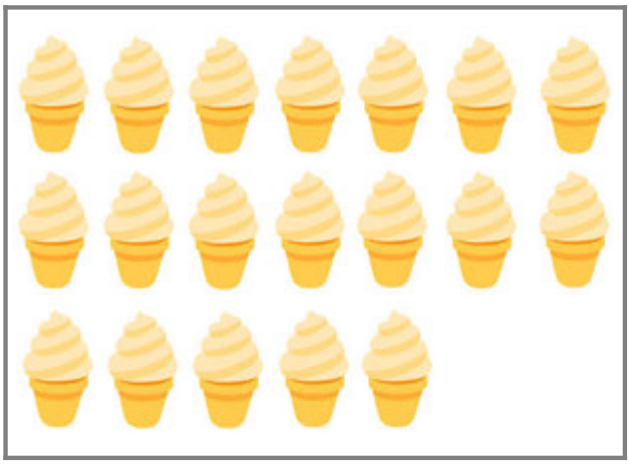

How many? _____

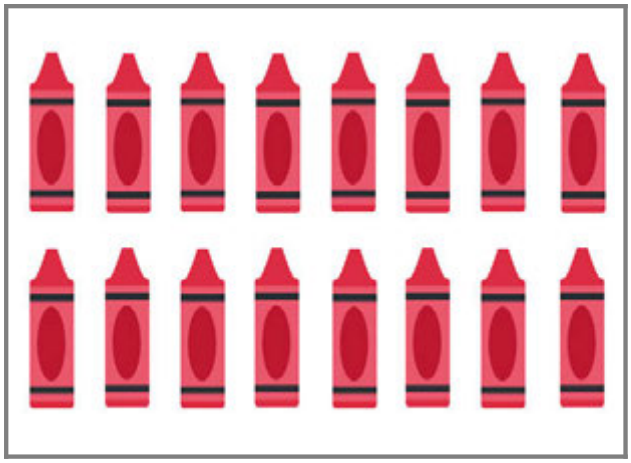

How many? _____

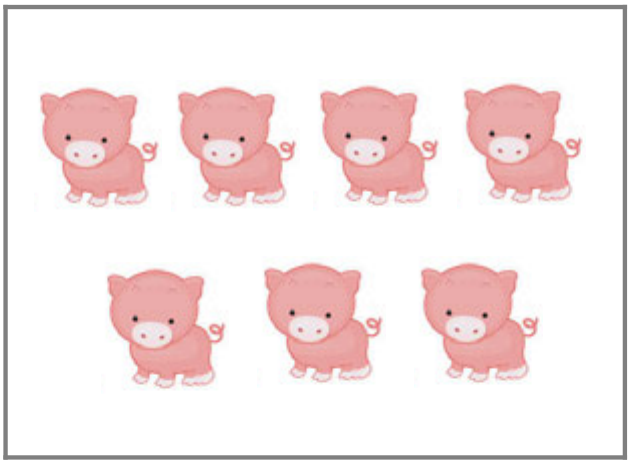

How many? _____

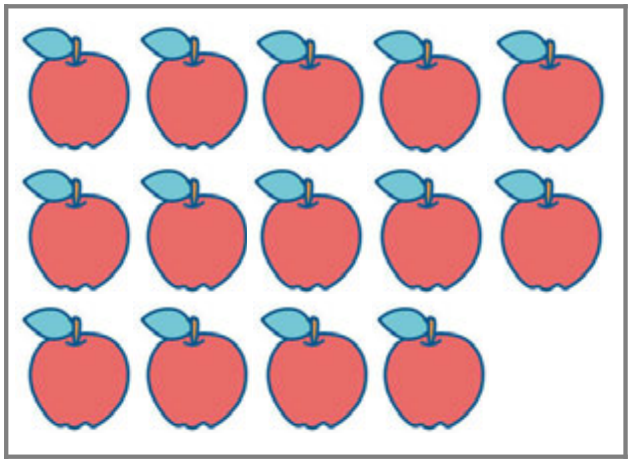

How many? _____

CCSS: 1.NBT.A.1

MathDiscovery

© 2018 MathDiscovery.com. All Rights Reserved
More worksheets at https://www.mathdiscovery.com