Name:_____

CLOCK WORK

I. Write the correct time as shown on the clock.

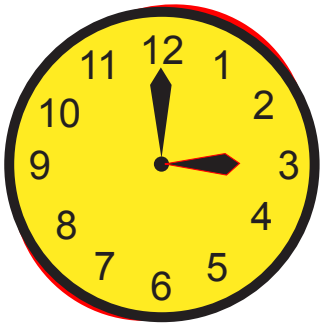

_____

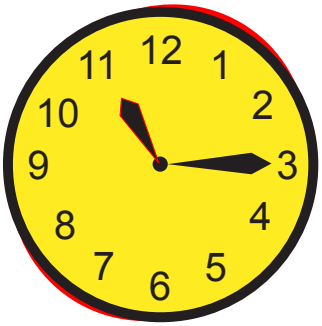

_____

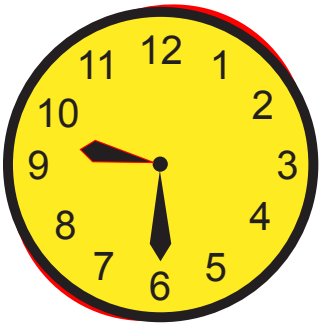

_____

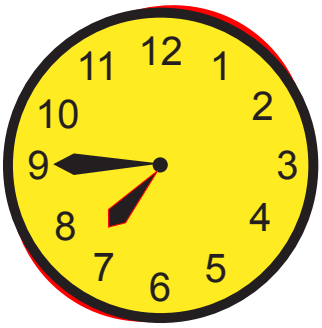

_____

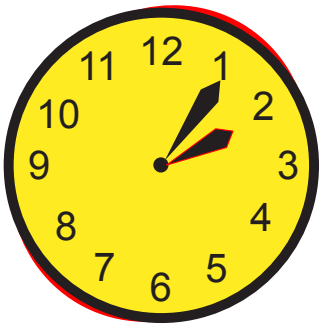

_____

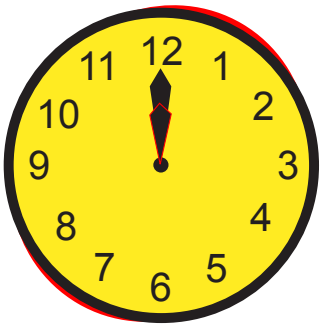

_____

2.

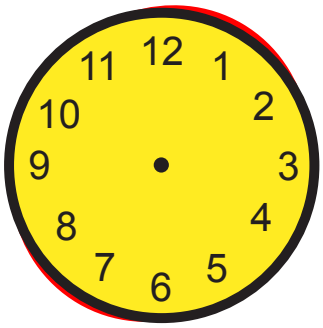

Draw the hands on the clock to show the time.

10:00

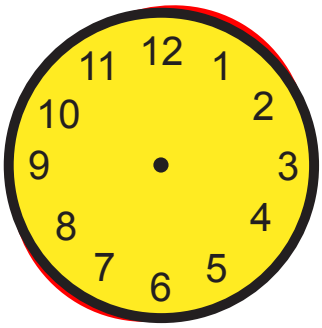

3:40

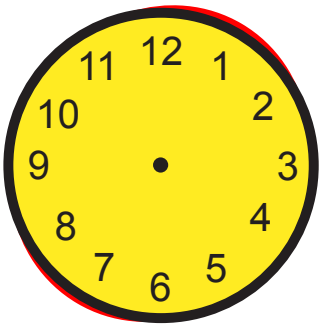

1:20

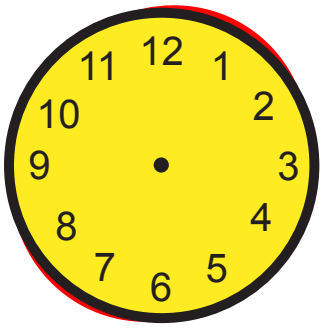

5:50

© 2018 MathDiscovery.com. All Rights Reserved
More worksheets at https://www.mathdiscovery.com

Name:_____

CLOCK WORK

I. Write the correct time as shown on the clock.

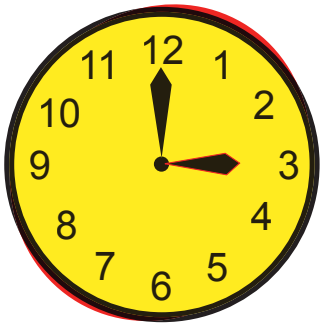

3:00

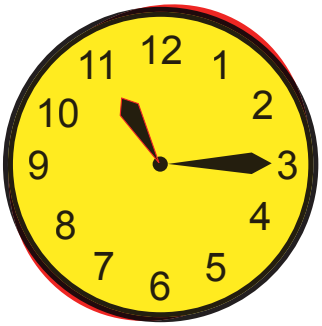

11:15

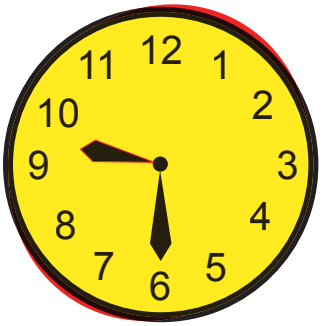

9:30

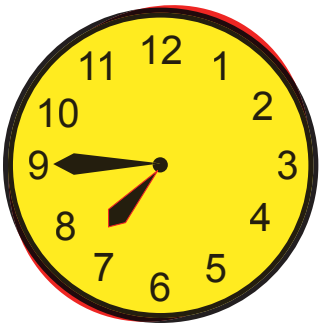

7:45

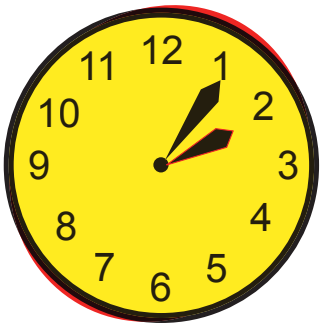

2:05

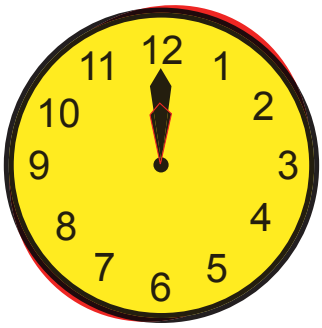

12:00

2.

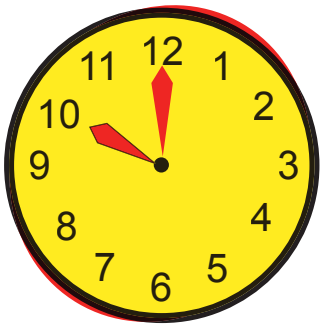

Draw the hands on the clock to show the time.

10:00

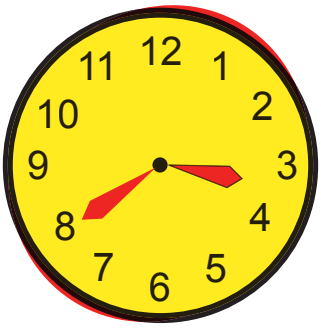

3:40

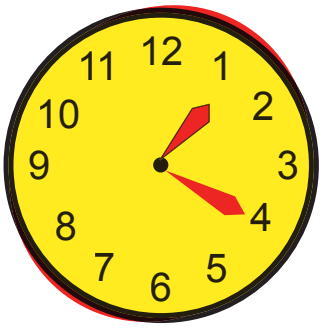

1:20

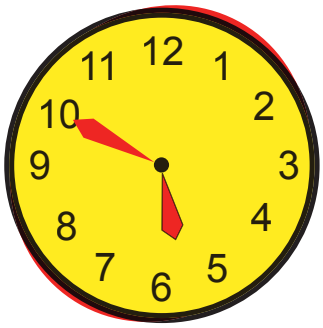

5:50

© 2018 MathDiscovery.com. All Rights Reserved
More worksheets at https://www.mathdiscovery.com